Hudební nauka pro 1.ročník ZUŠ
pracovní sešit

1.kapitola

Procvič si psaní not:

1.

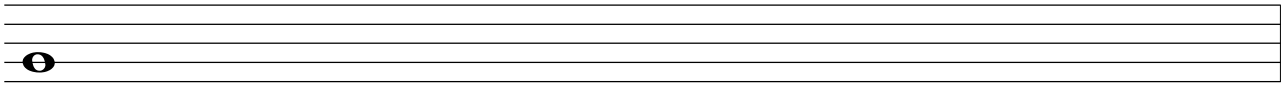

2.

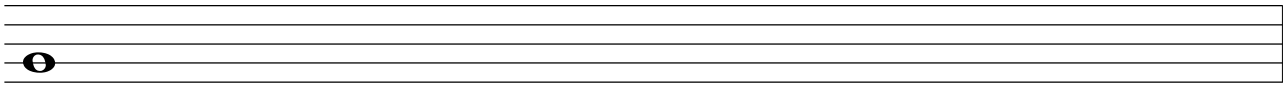

3.

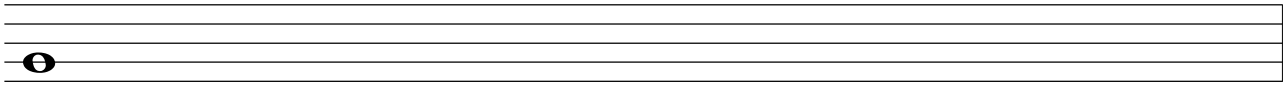

4.

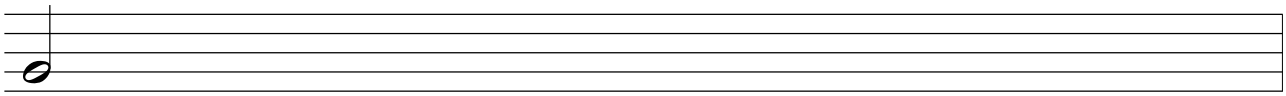

5.

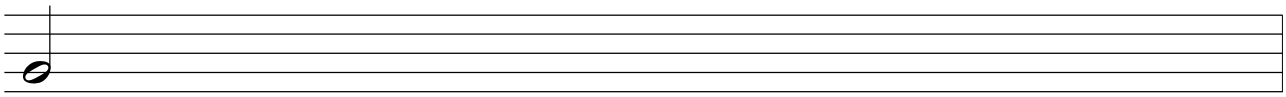

6.

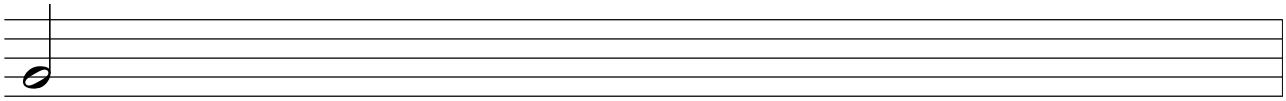

7.

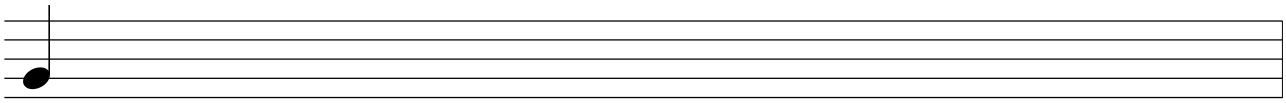

8.

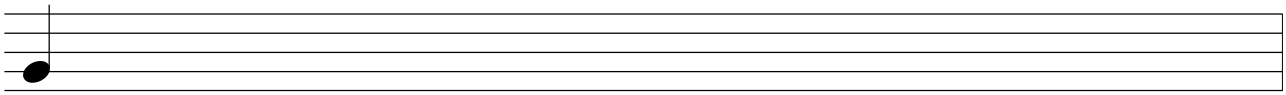

9.

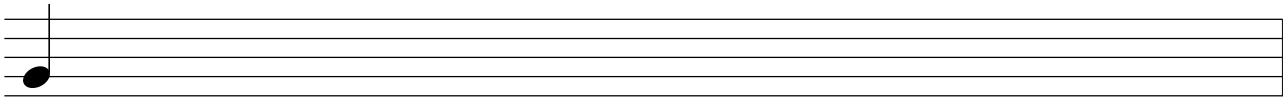

10.

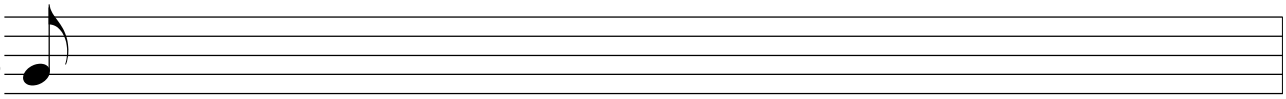

11.

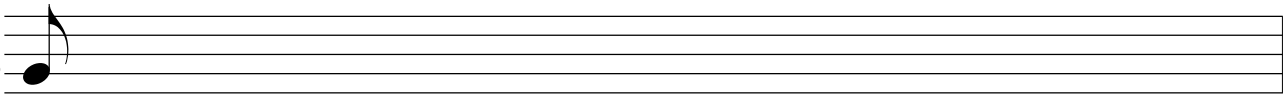

12.

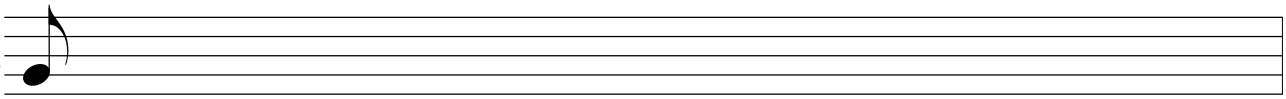

A stejně tak si procvič psaní pomlk:

13.

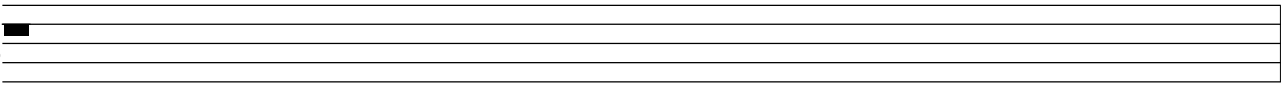

14.

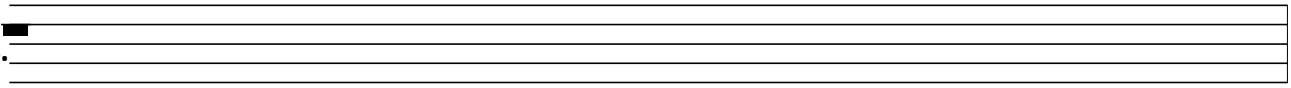

15.

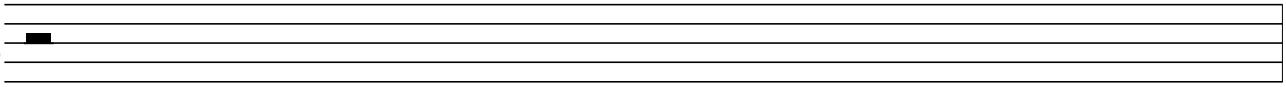

16.

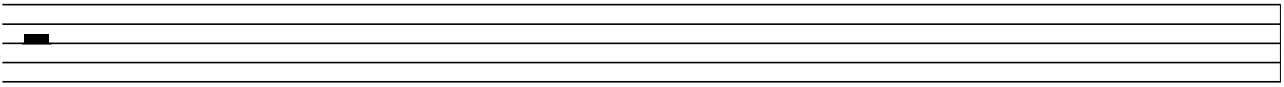

17.

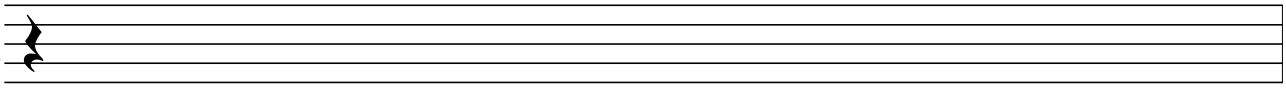

18.

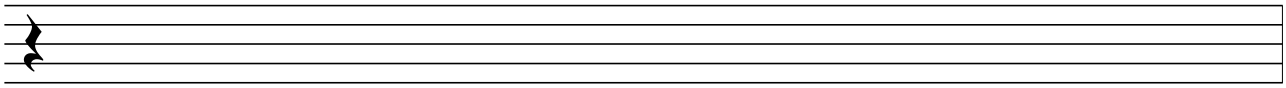

19.

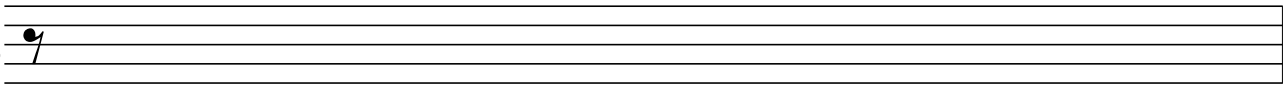

20.

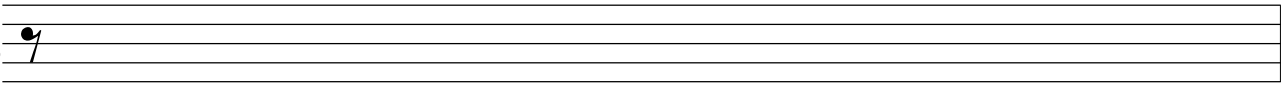

Pod každou notu napiš číslem počet dob, na které trvá:

21.

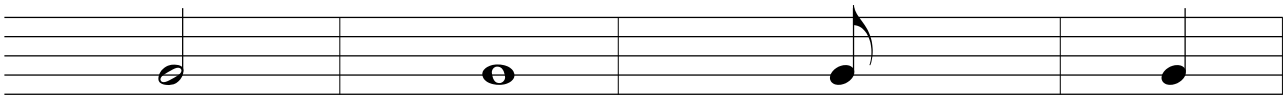

K číslům napiš správné noty a jejich pomlky:

22.

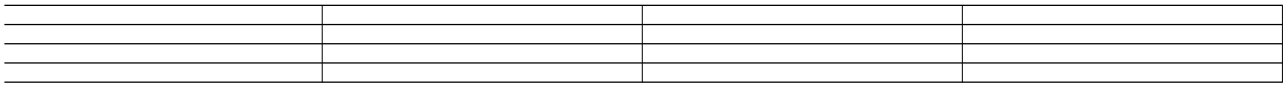

2 1 4 1/2

Vybarvi takty:
s půlovou notou červeně, se čtvrťovou modře, s osminovou zeleně a s celou žlutě:

23.

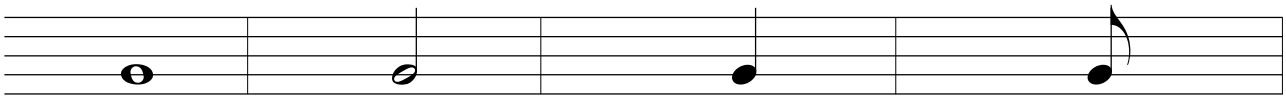

Procvič si houslový klíč: Kolik klíčů se ti vešlo do notové osnovy? Zapiš číslem pod notovou osnovu.

24.

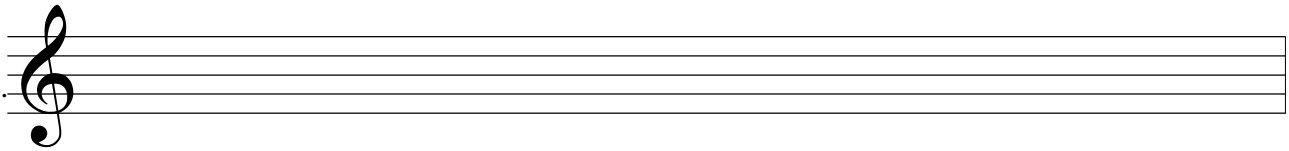

Zapiš notovu abecedu od c1 do c2

25.

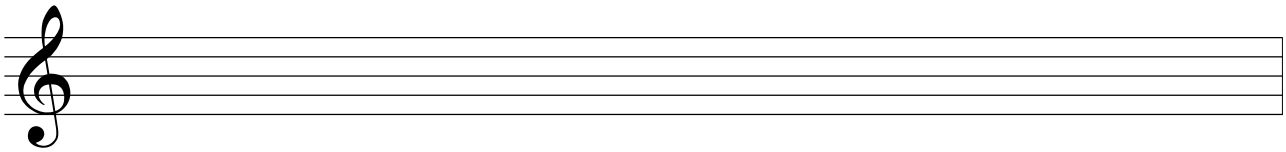

Zkus si ji zapsat také pozpátku:

26.

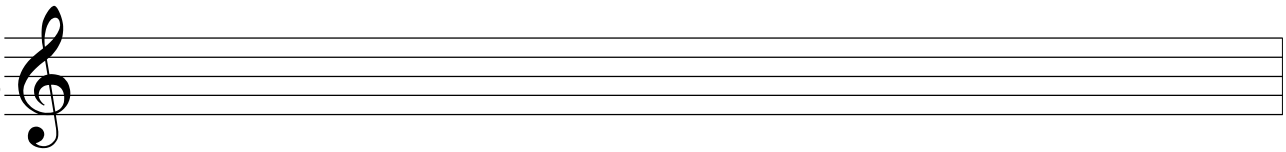

Zapiš nebo popiš noty:

27.

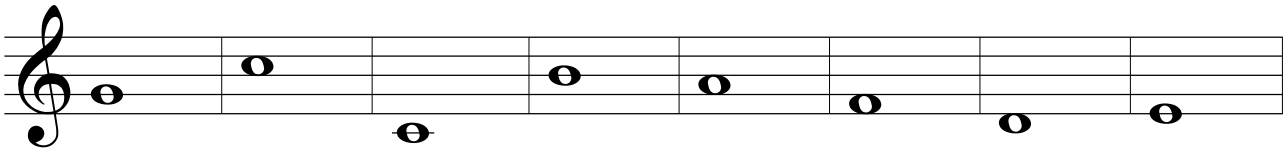

28.

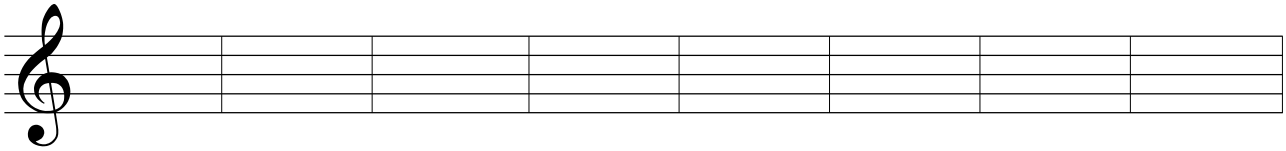

e1 f1 c1 h1 a1 d1 c2 g1

29.

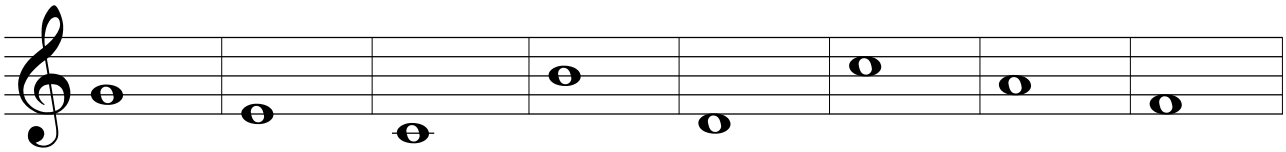

30.

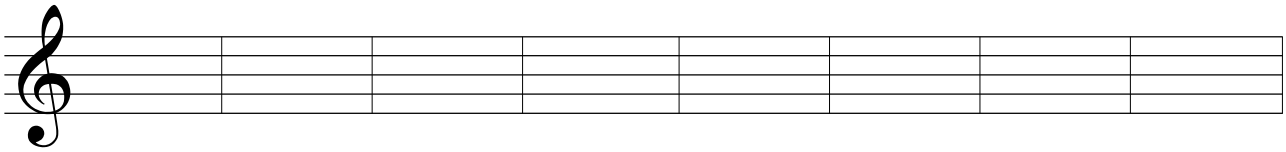

c2 e1 c1 g1 h1 f1 d1 a1

31.

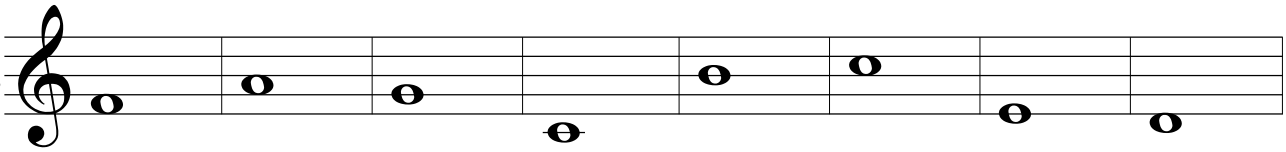

32.

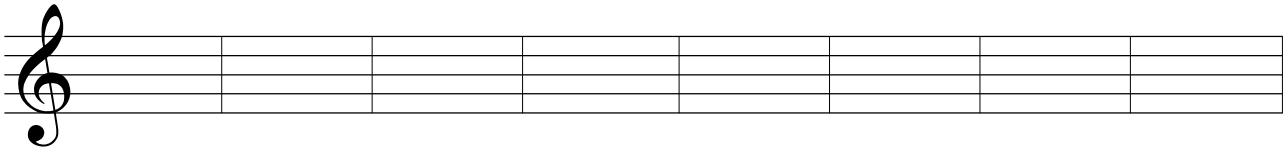

h1 e1 c2 a1 c1 d1 f1 g1

33.

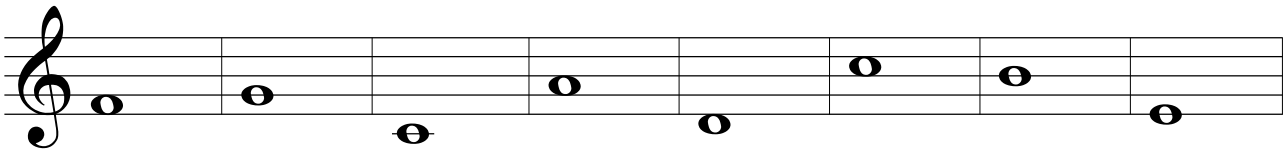

34.

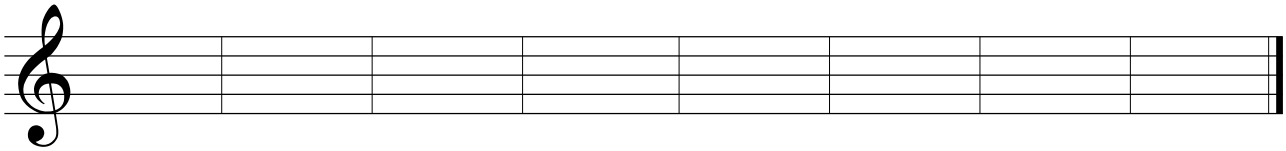

a1 e1 c2 g1 h1 f1 a1 h1

2.kapitola

Zapiš nebo popiš noty:

1.

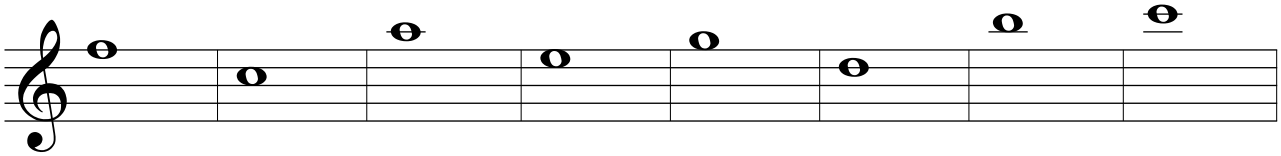

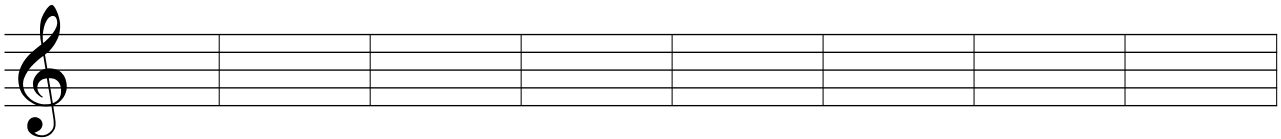

c2 e2 d1 d2 c3 c1 g1 h1

2.

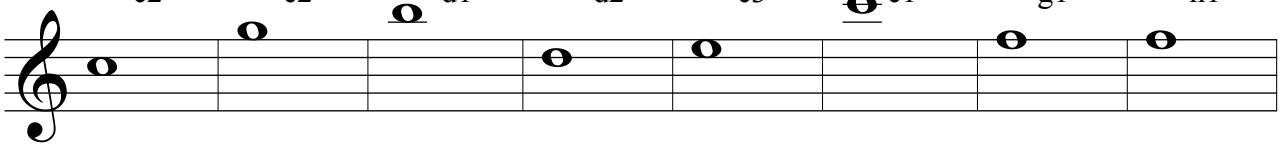

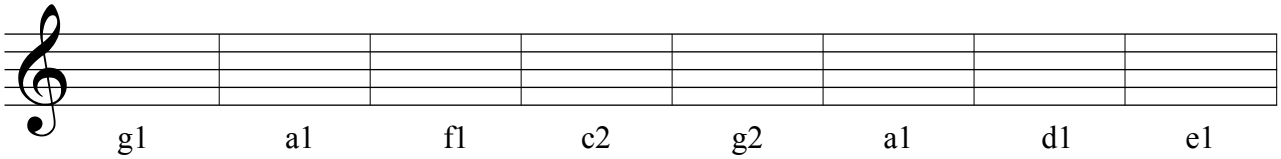

g1 a1 f1 c2 g2 a1 d1 e1

3.

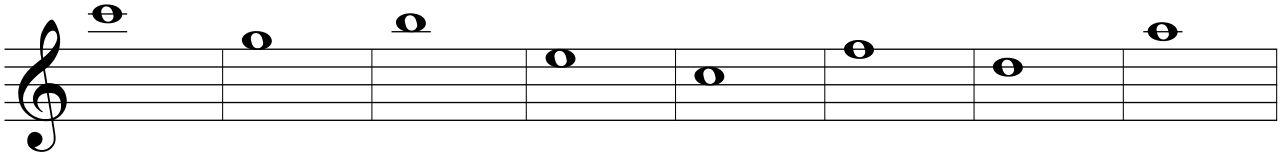

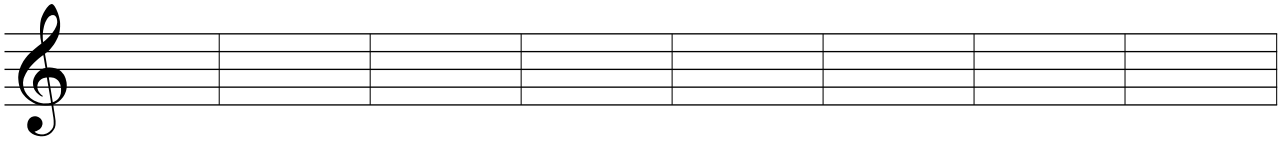

f2 c1 e1 h2 a2 e2 g2 f1

4.

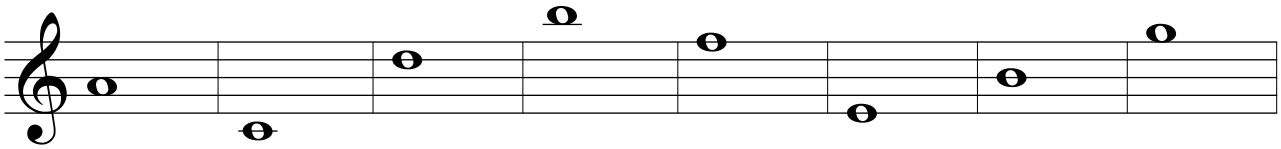

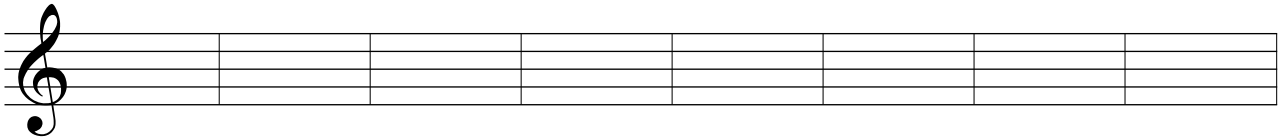

a1 e1 g1 c2 d2 a2 g1 f1

5.

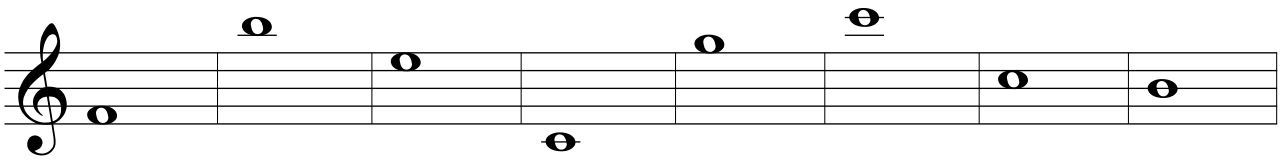

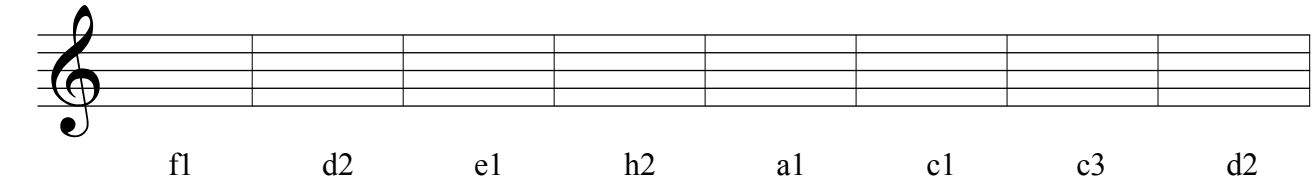
f1 d2 e1 h2 a1 c1 c3 d2

6. 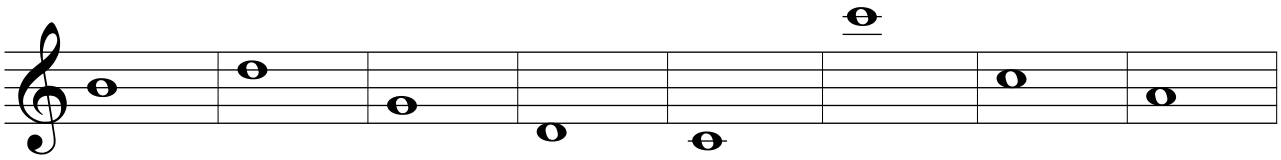

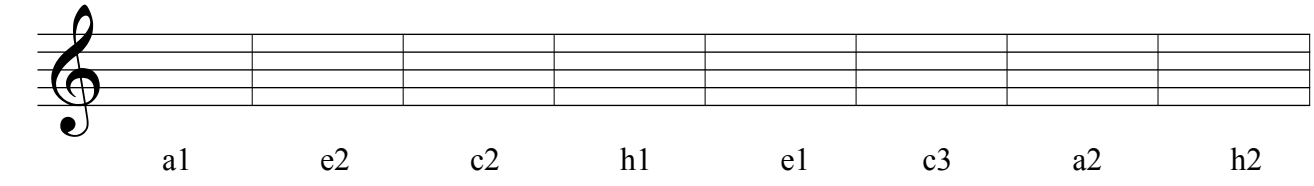
a1 e2 c2 h1 e1 c3 a2 h2

7. 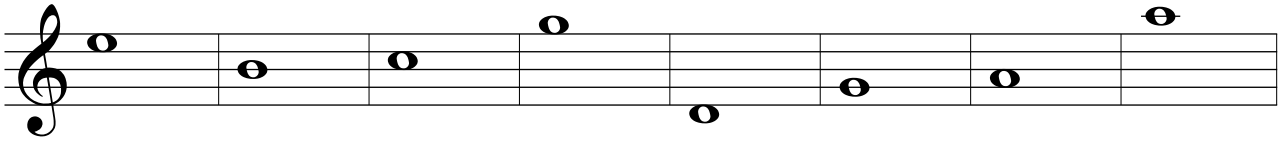

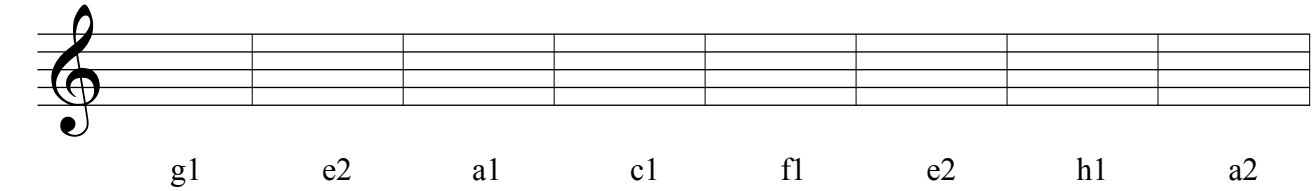
g1 e2 a1 c1 f1 e2 h1 a2

8. 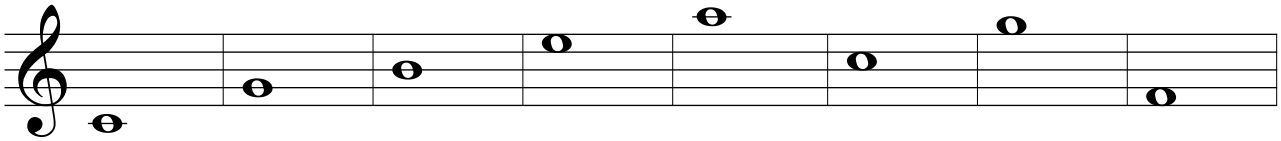

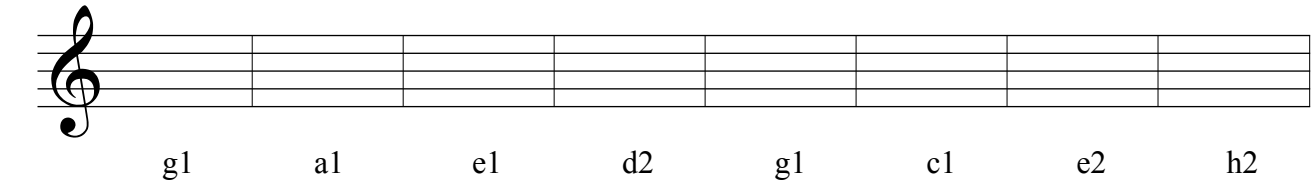
g1 a1 e1 d2 g1 c1 e2 h2

9. 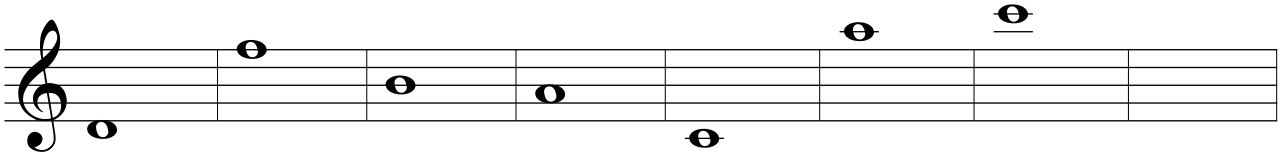

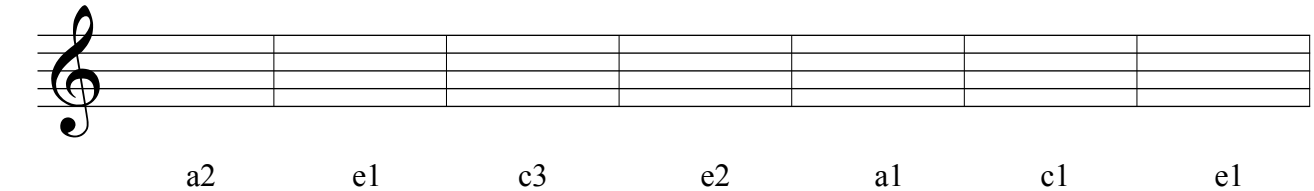
a2 e1 c3 e2 a1 c1 e1

Vyteskej rytmus. Nezapomeň si pečlivě počítat:

10.

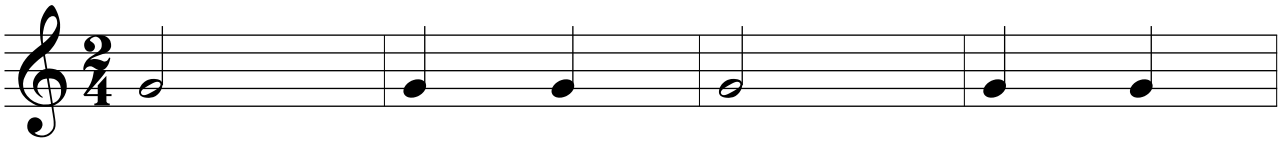

11.

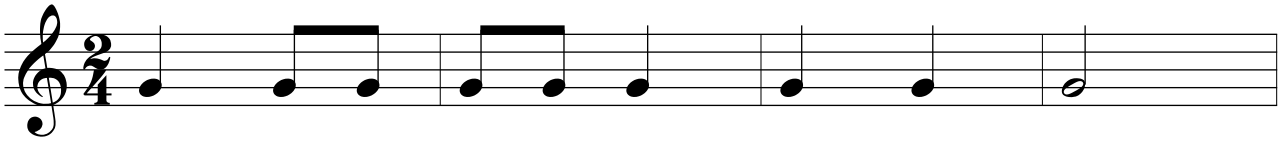

12.

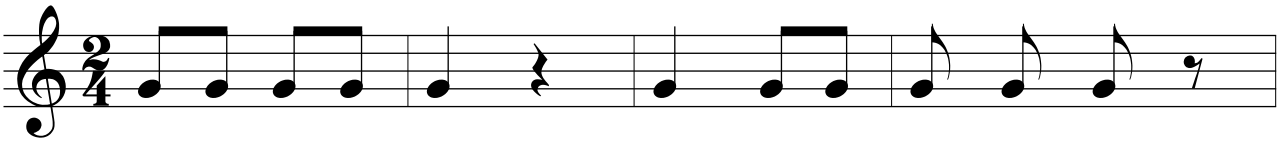

13.

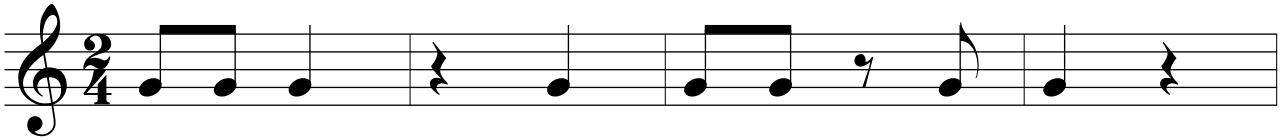

Doplň takty tak, aby v každém byl správmý počet dob:

14.

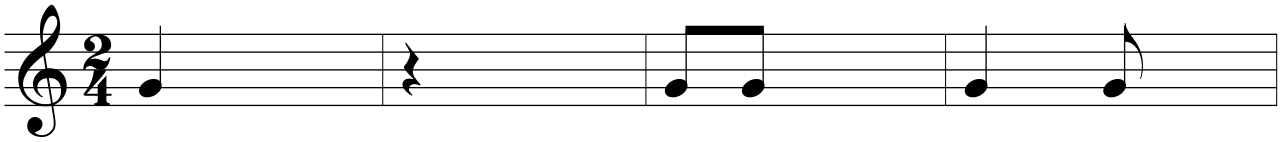

15.

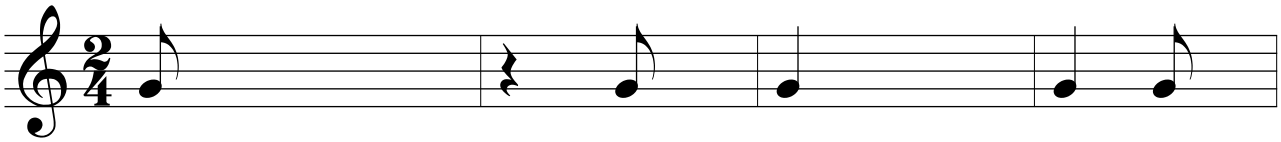

16.

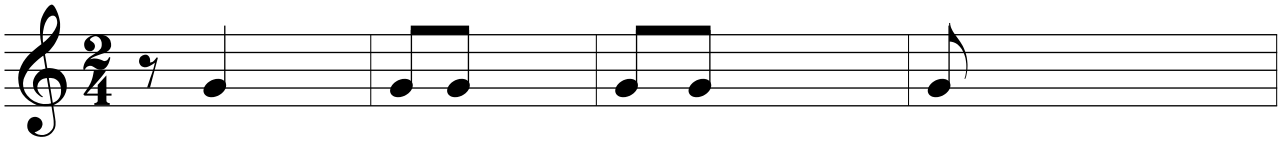

17.

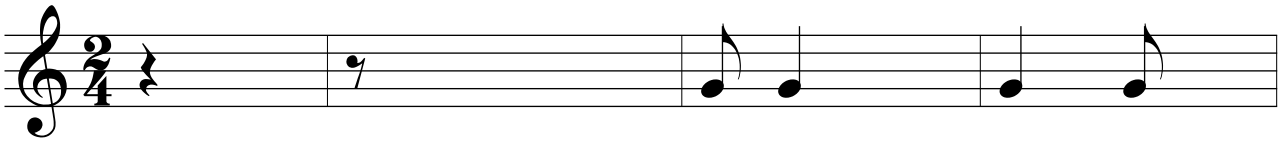

Vytleskej rytmus:

18.

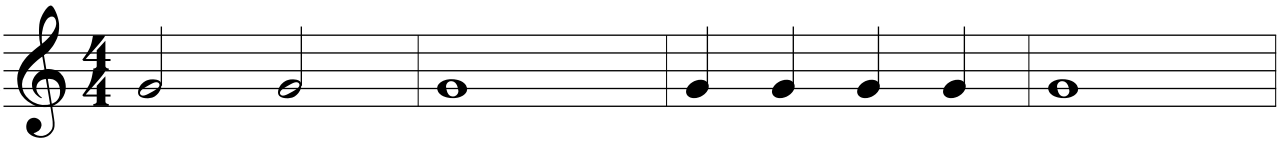

19.

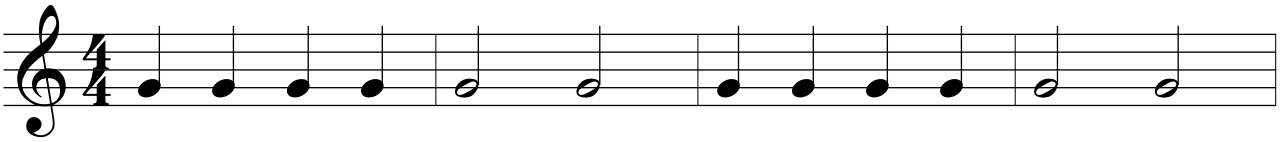

20.

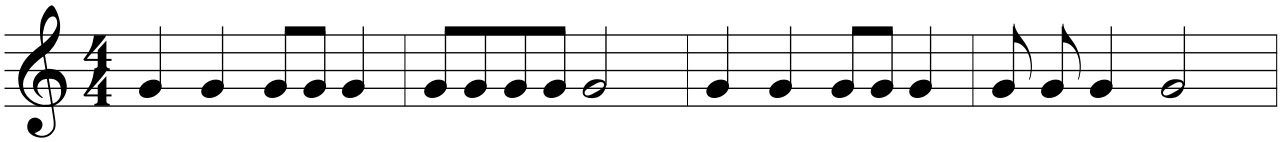

21.

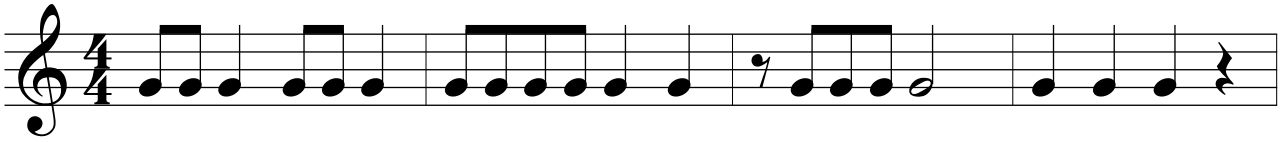

22.

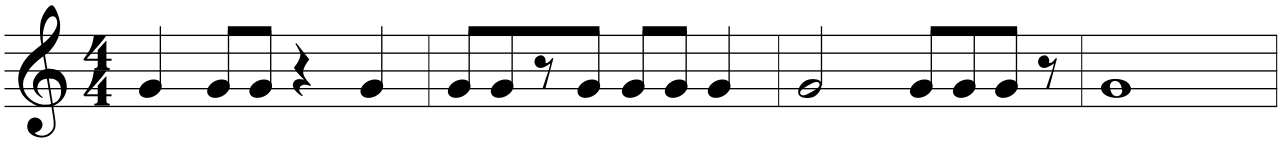

23.

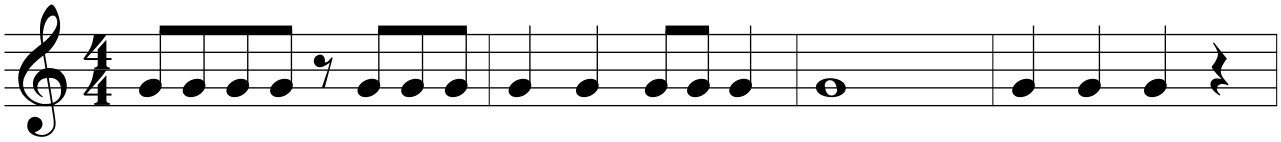

24.

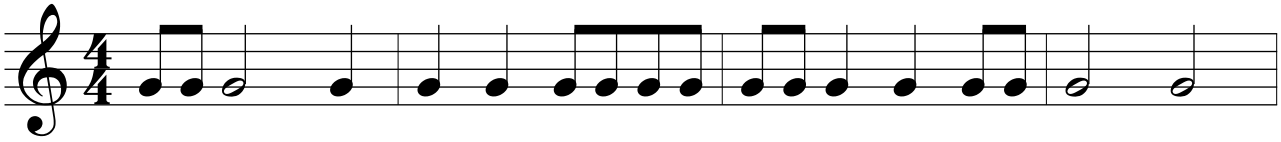

25.

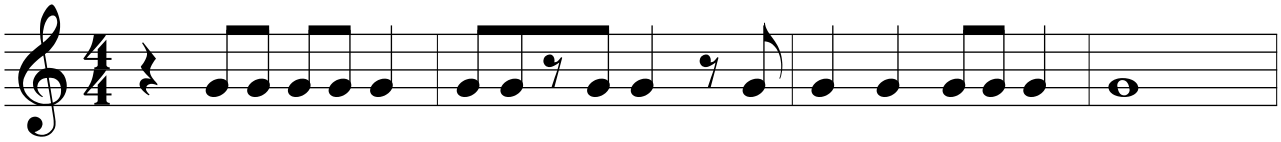

Doplň takty:

26.

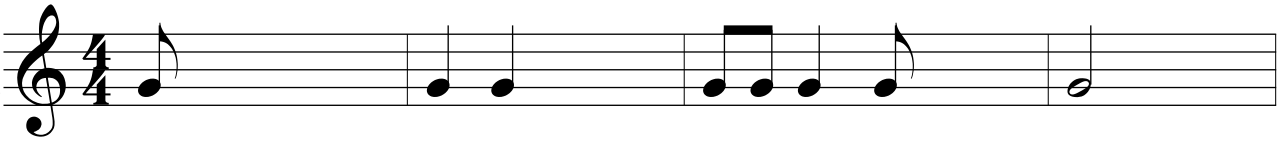

27.

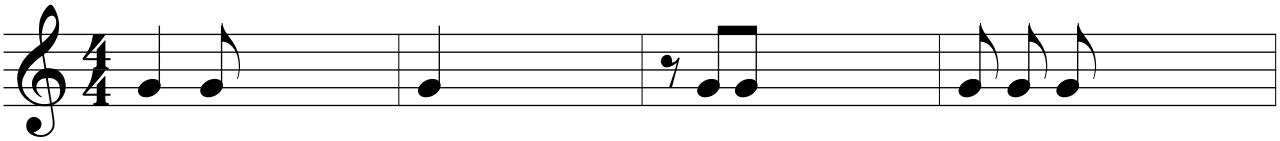

28.

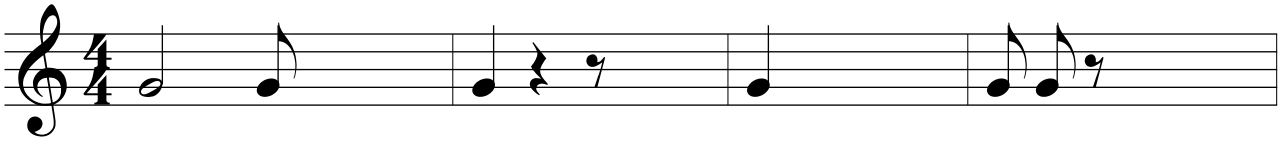

29.

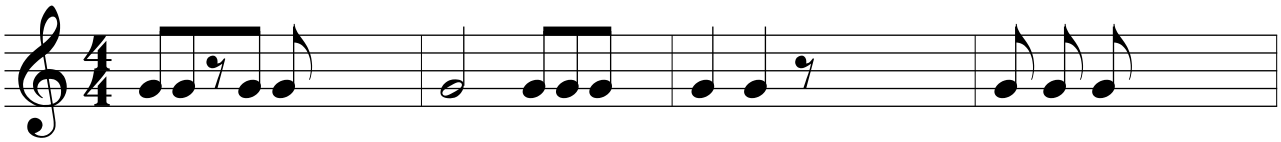

30.

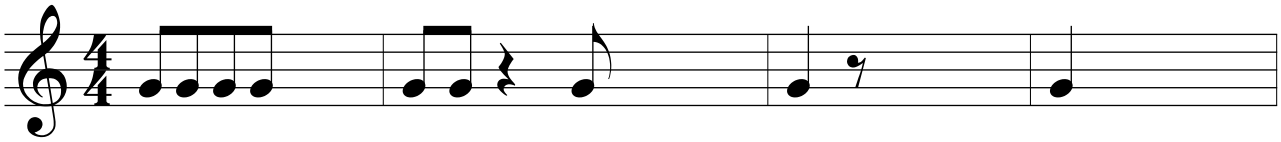

31.

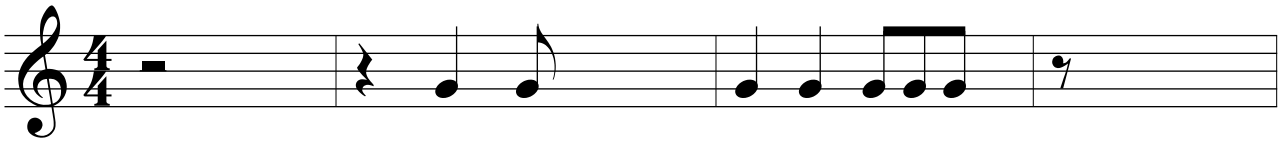

32.

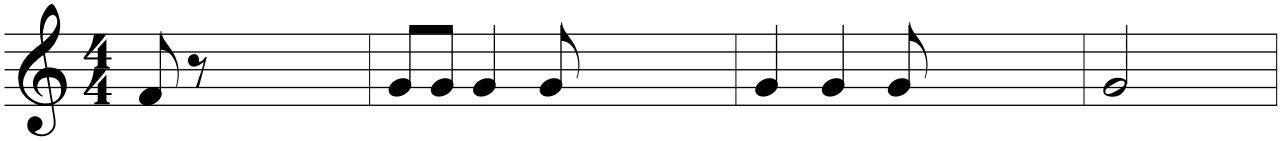

33.

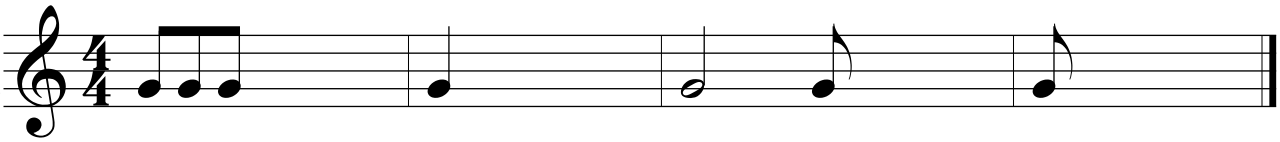

3.kapitola

Zapiš nebo popiš noty:

1.

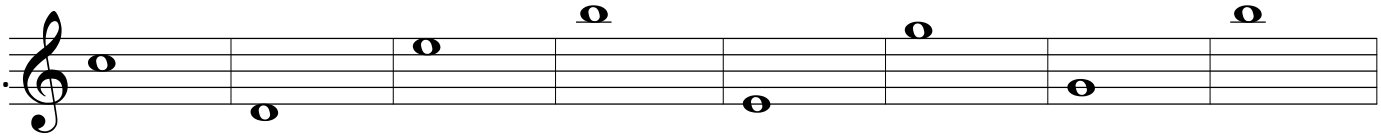

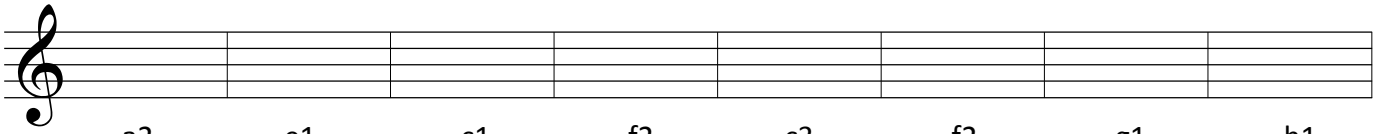

a2 e1 c1 f2 c3 f2 g1 h1

2.

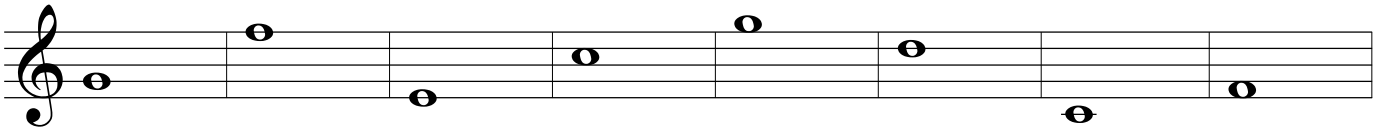

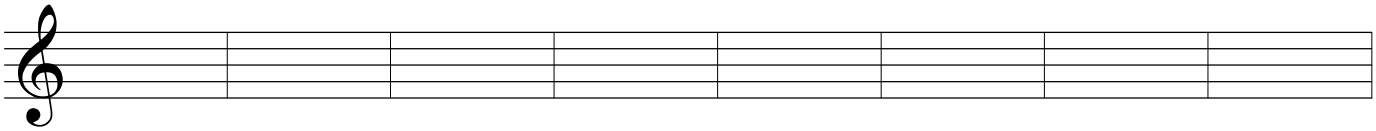

d2 e2 f1 g2 e1 c1 h2 d1

3.

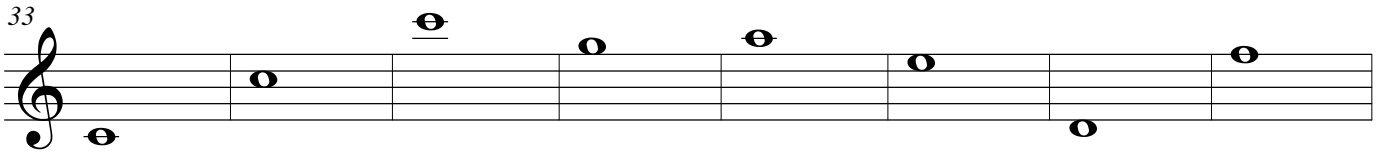

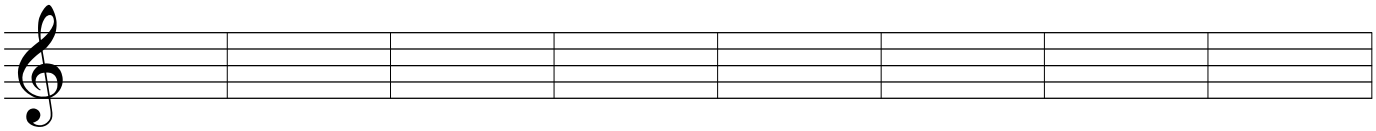

f2 h1 e1 c2 f2 c3 e2 g1

4.

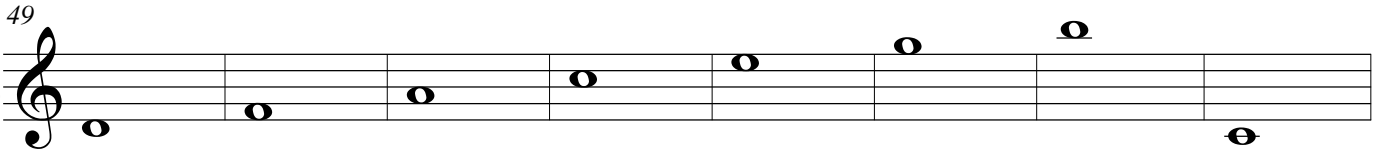

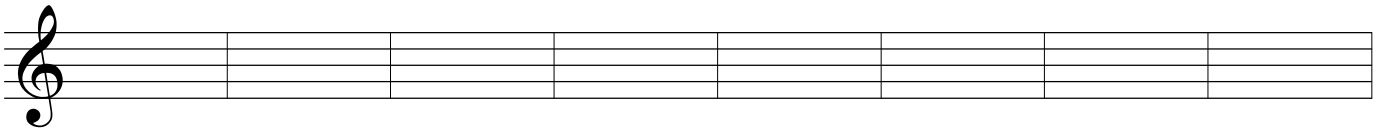

c3 c1 c2 f2 a1 e2 g2 e1

Vytleskej rytmus:

5.

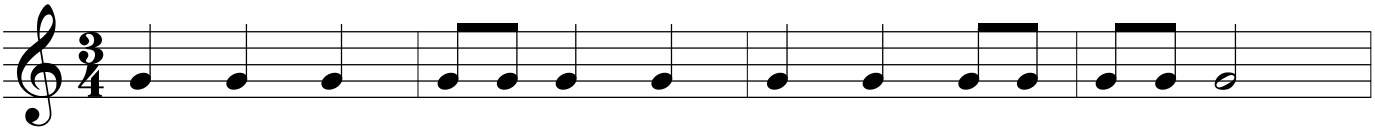

6.

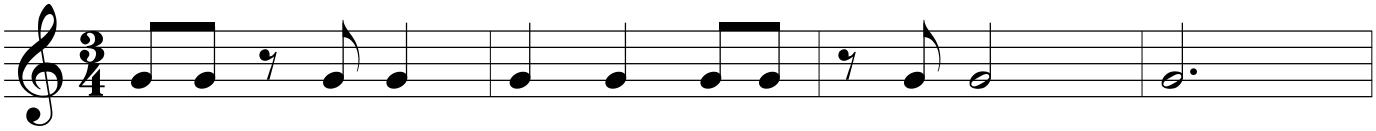

7.

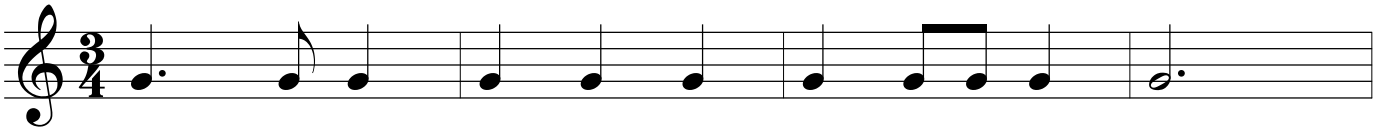

8.

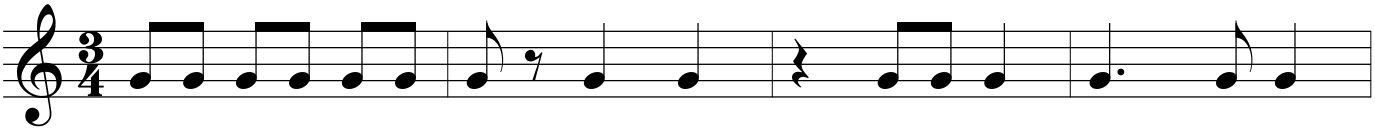

Doplň takty:

9.

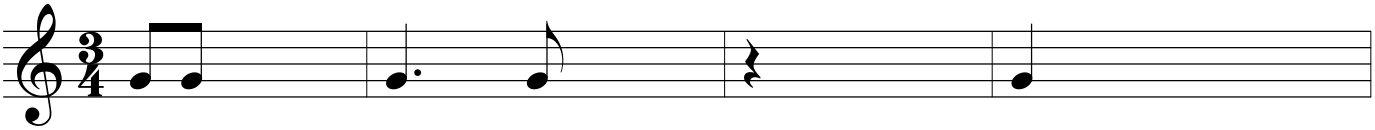

10.

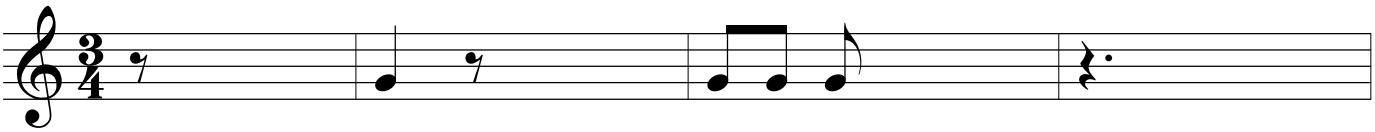

11.

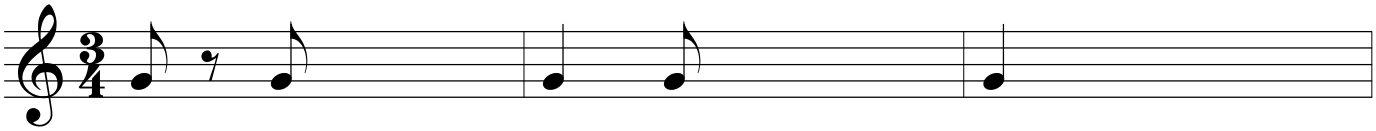

12.

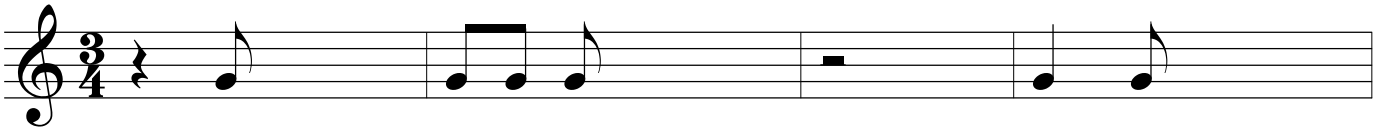

13.

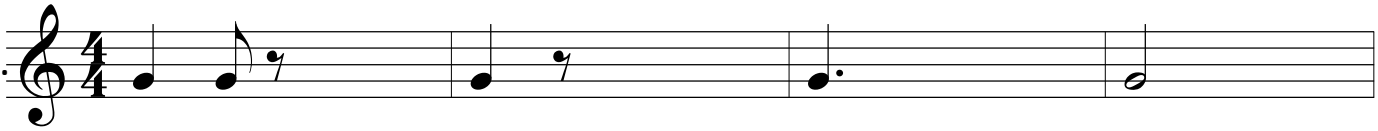

14.

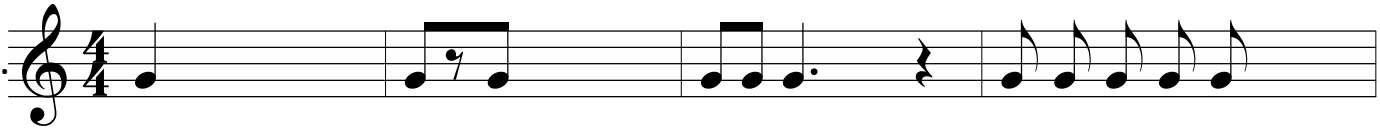

15.

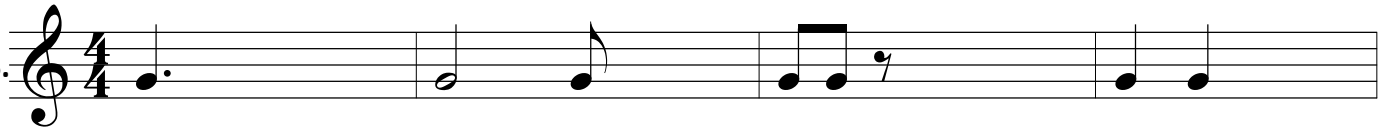

16.

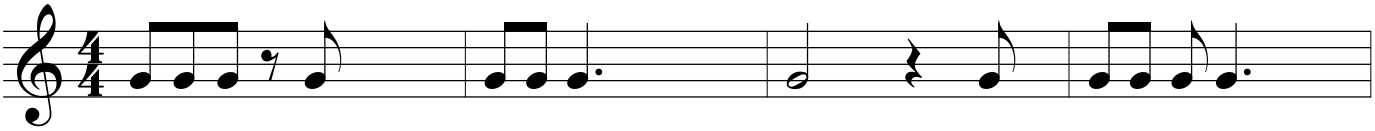

Doplň noty do stupnice C dur, označ půltóny a vytvoř T5:

17.

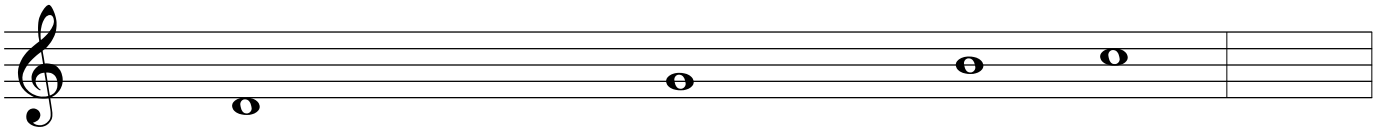

18.

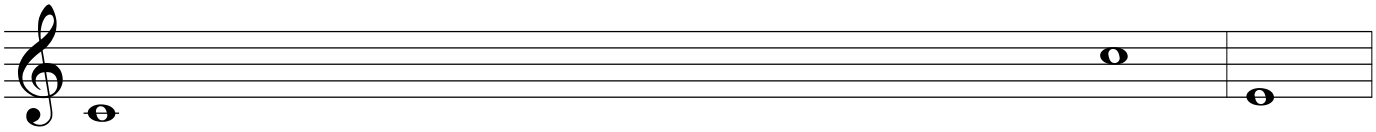

19. Poslouchej a zapiš celý tón a nebo půltón:

1._____ 2._____ 3._____

4._____ 5._____ 6._____

20. Kolik slyšíš tónů?

1._____ 2._____ 3._____

4. _____ 5._____ 6._____

21. Co je takt? _____

_____

Co znamená tečka u noty?_____

_____

Co je pomlka? _____

_____

Zapiš k hlavičkám nožičky správným směrem:

22.

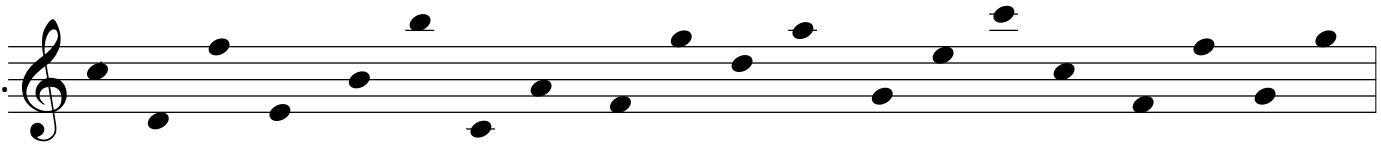

23.

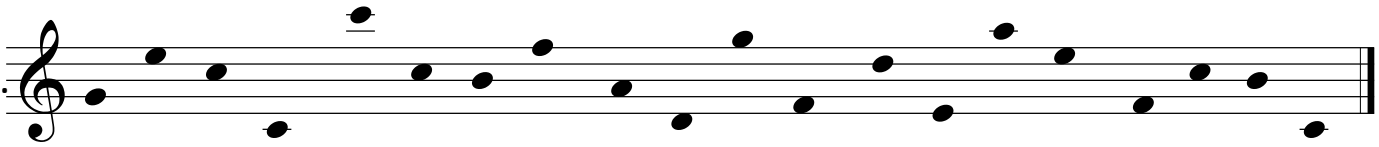

4.kapitola

Zapiš nebo popiš noty:

1.

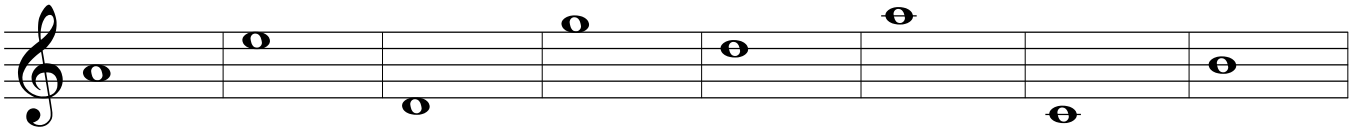

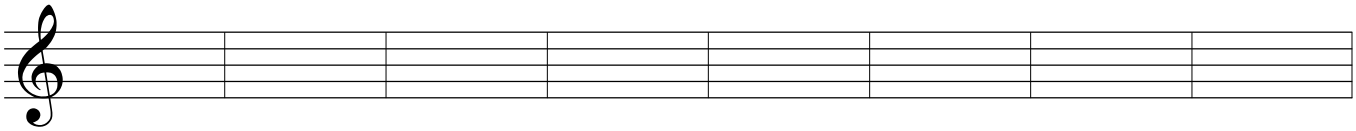

e1 g1 a1 a2 h1 f2 h1 c1

2.

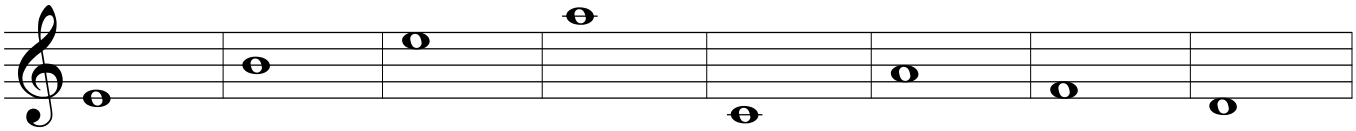

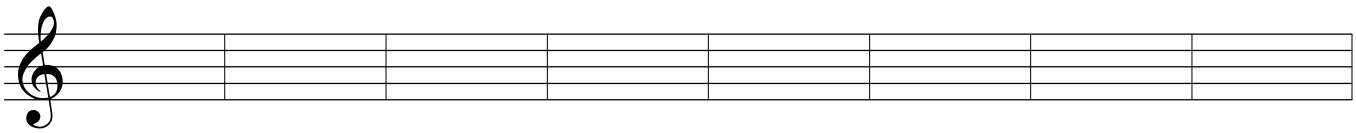

h1 e1 d2 d1 e2 g2 c1 h2

3.

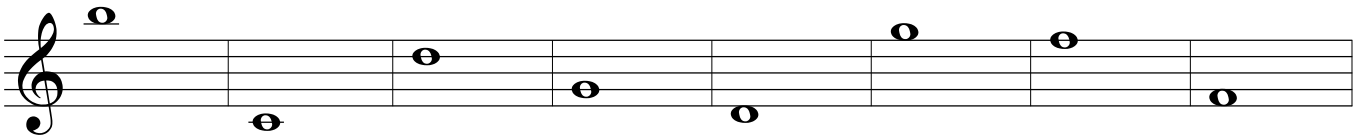

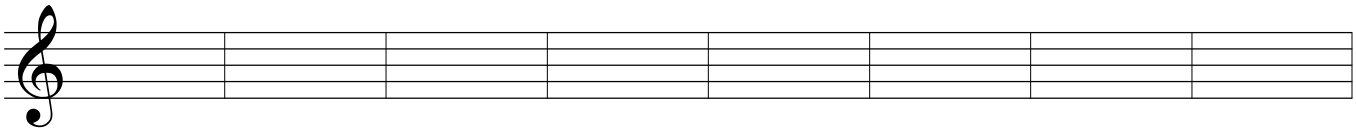

g1 c1 a1 a2 c3 h2 e1 e2

4.

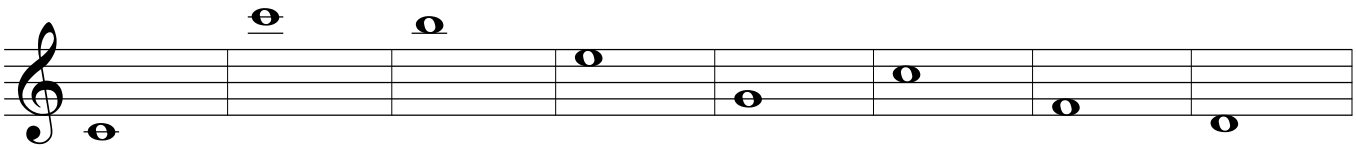

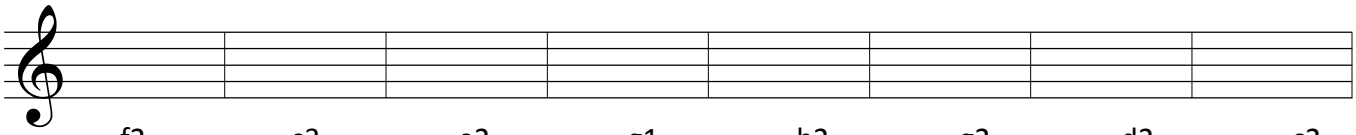

f2 c3 e2 g1 h2 g2 d2 c2

5.

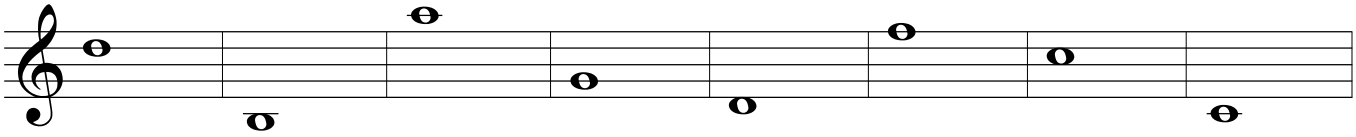

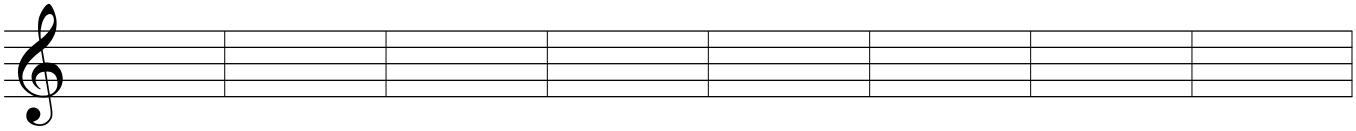

a c3 g1 e1 f2 c2 h a1

6.

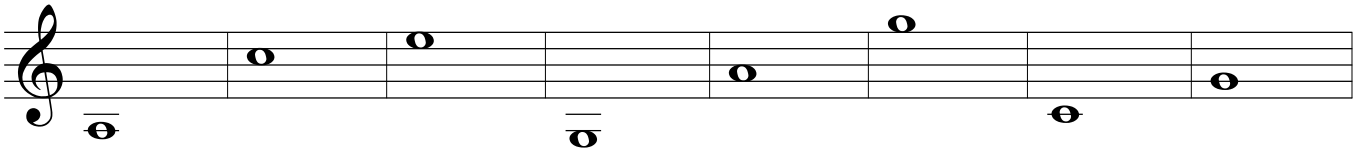

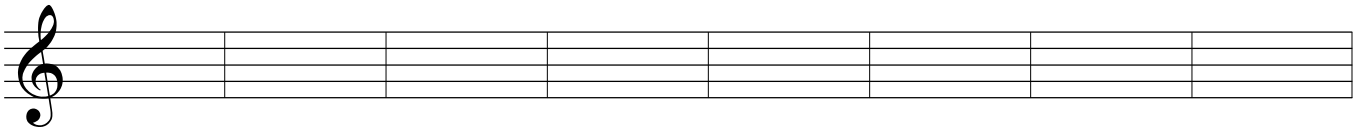

g e2 h2 g1 e1 g1 f2 a

Vytleskej rytmus:

7.

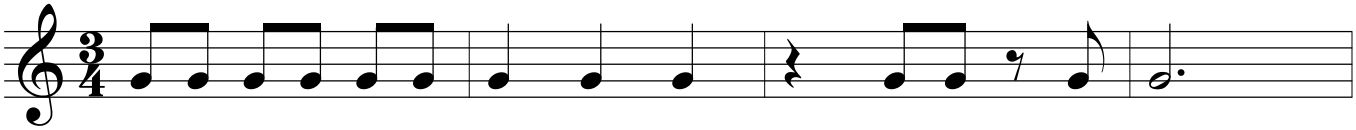

8.

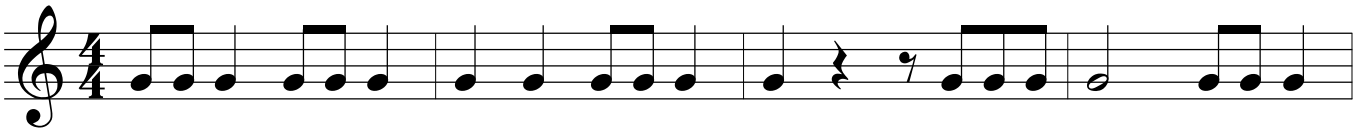

9.

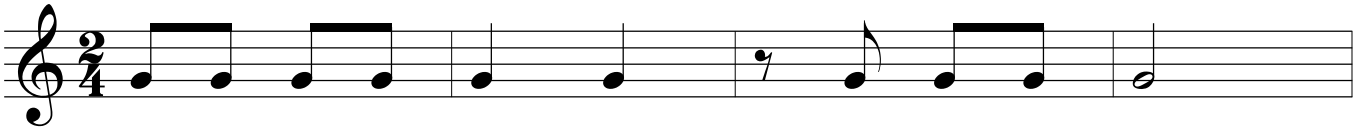

10.

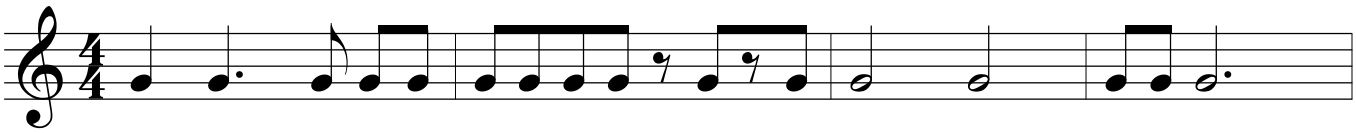

Doplň takty:

11.

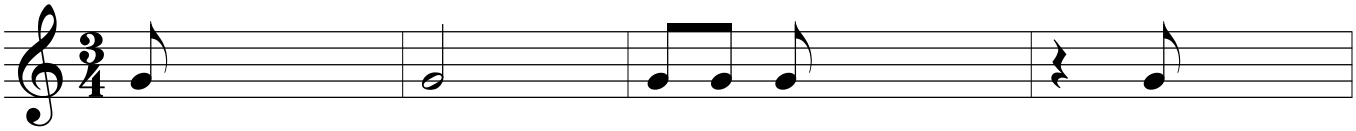

12.

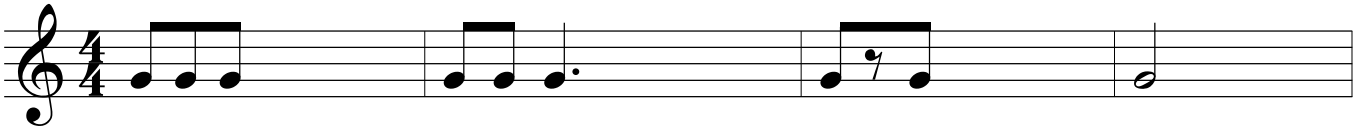

13.

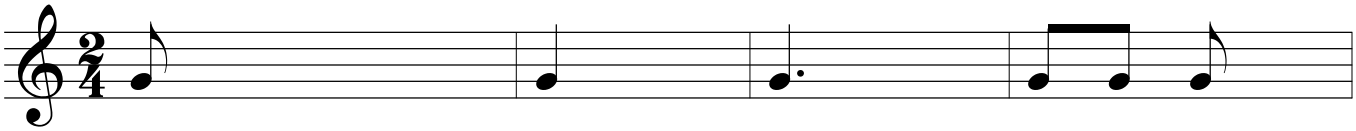

14.

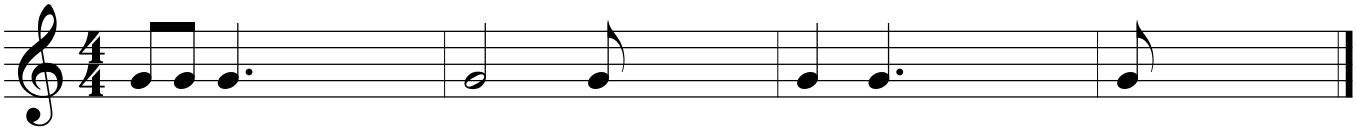

15. Vysvětli:
-repetice, mezzoforte, staccato, tenuto, crescendo, decrescendo

-tónina, stupnice, T5

-malá oktáva, půltón a celý tón

Nakresli svůj hudební nástroj!

pololetní opakování
leden

Napiš nebo popiš noty:

1.

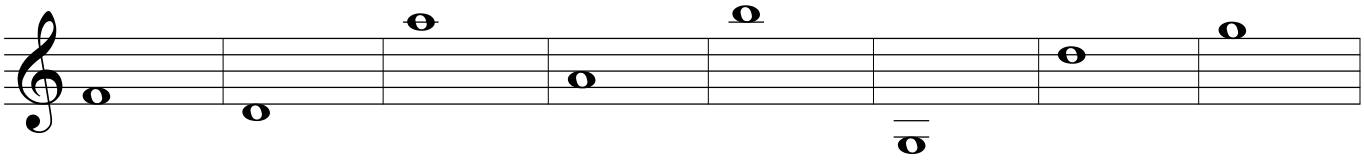

a e1 h1 f1 c2 c3 g f2

2.

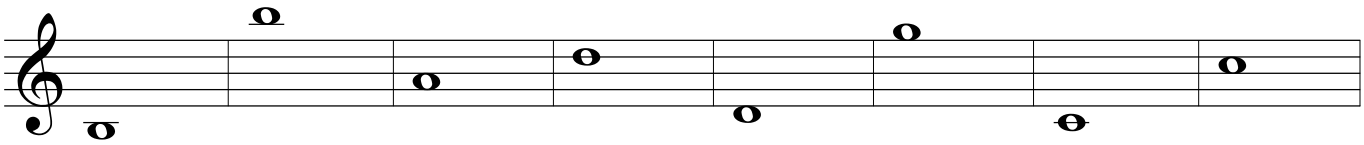

g e1 a2 h c3 h1 f2 h2

3.

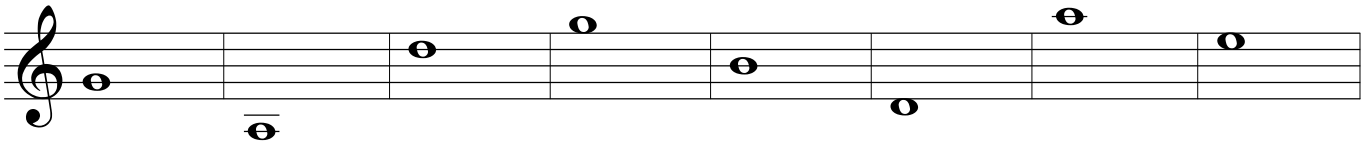

e1 c2 g1 d2 c3 a d1 h2

4.

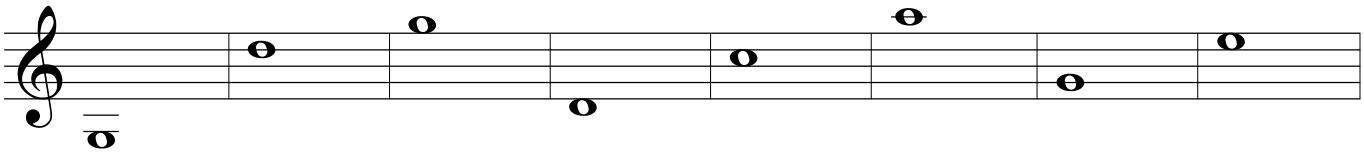

g a h g2 a2 h2 d1 c2

Doplň takty:

5.

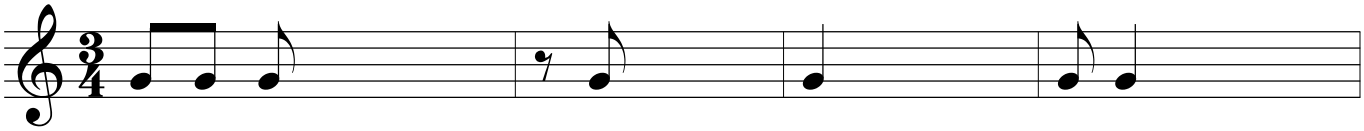

6.

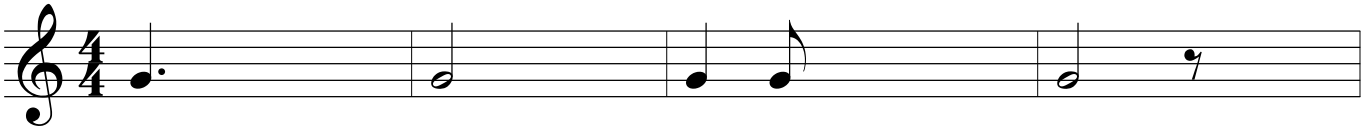

7.

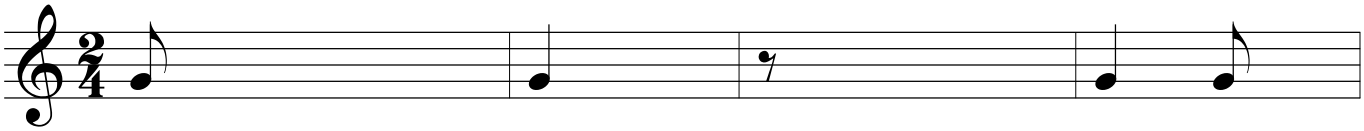

8.

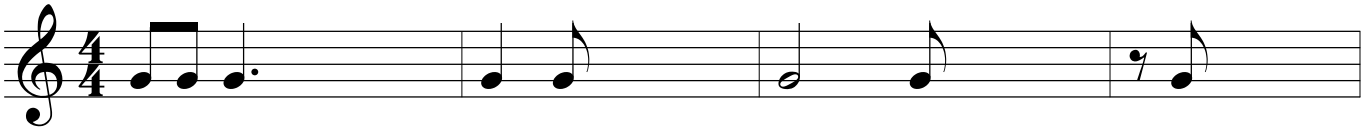

9.

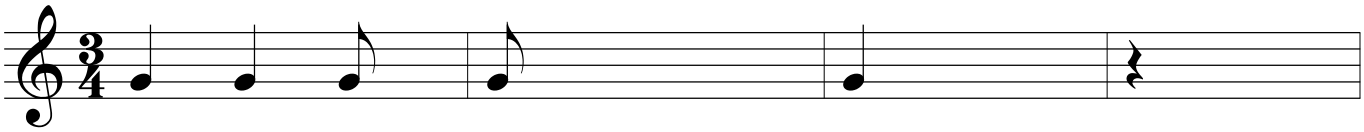

10.

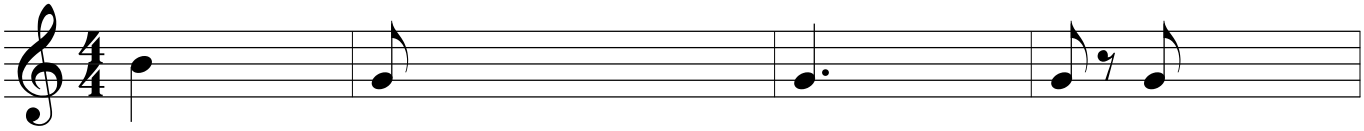

11.

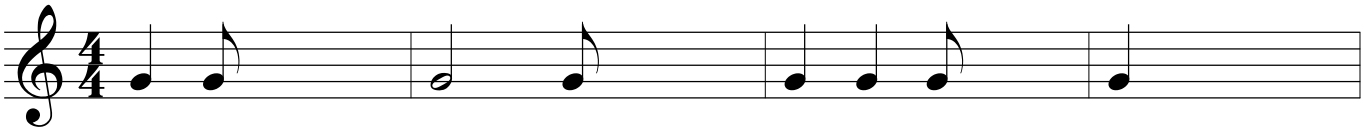

12.

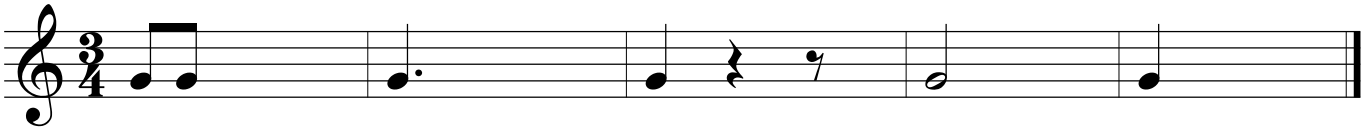

5.kapitola

Zapiš nebo popiš noty:

2.

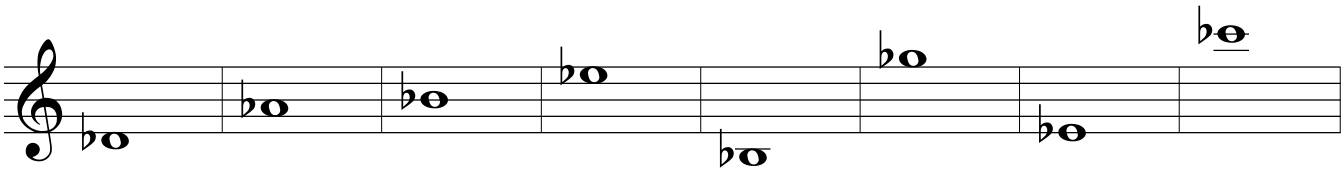

fis1 as2 gis2 b2 fes2 as gis cis3 dis1

3.

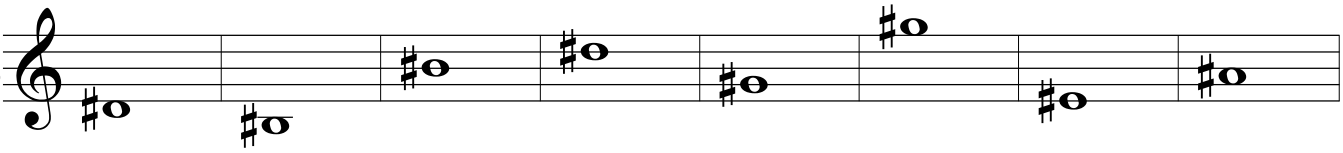

as2 es1 es2 ges2 ais1 gis2 fis1 fes2

4.

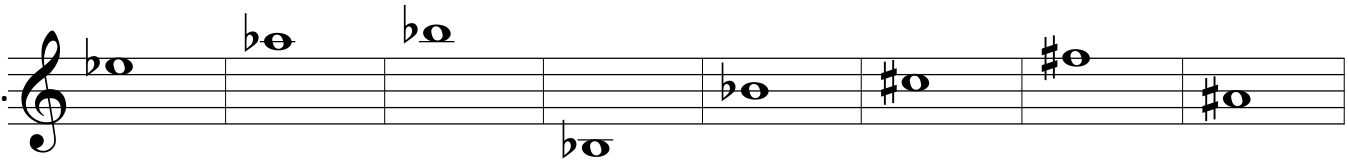

ges1 des2 ais b1 dis2 as2 fis1 fis2

5.

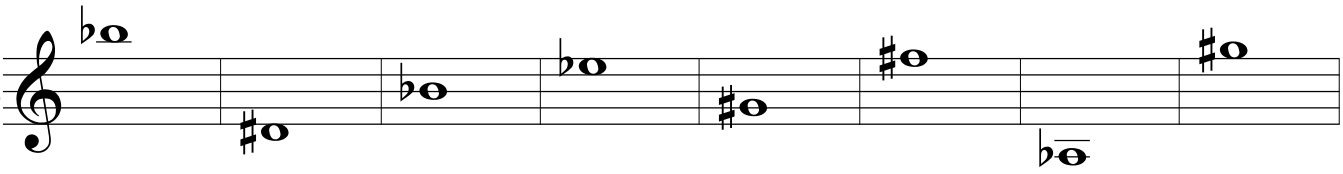

6.

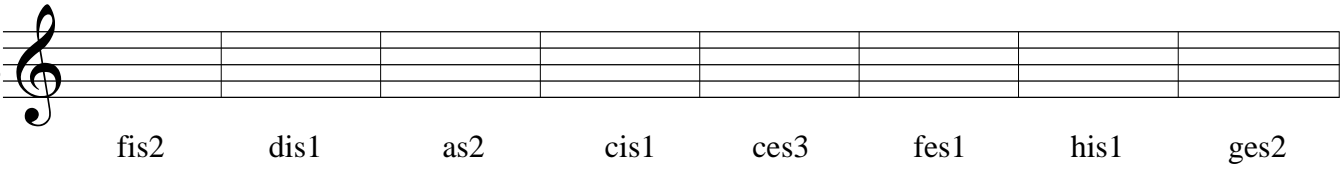

fis2 dis1 as2 cis1 ces3 fes1 his1 ges2

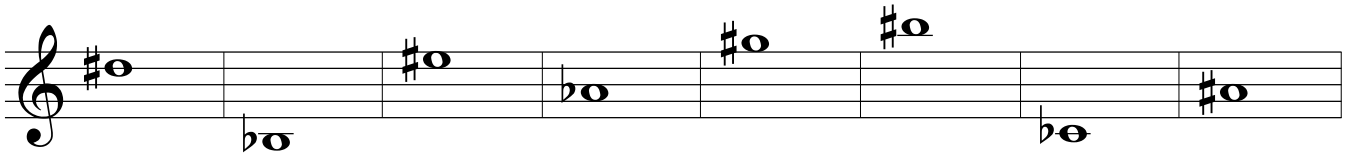

7.

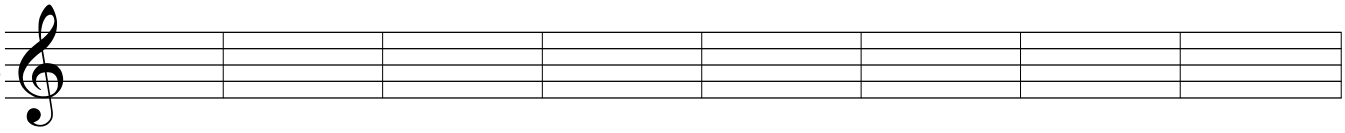

fis2 des1 dis2 b as as2 es2 eis1

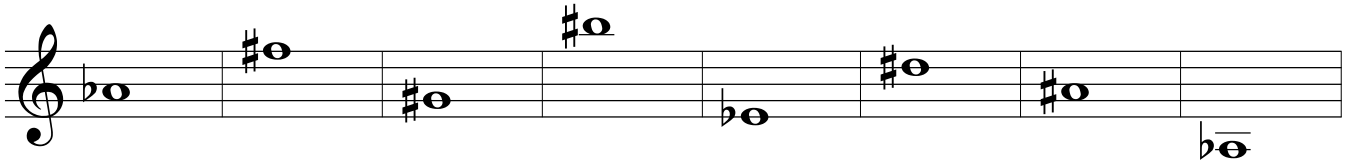

8.

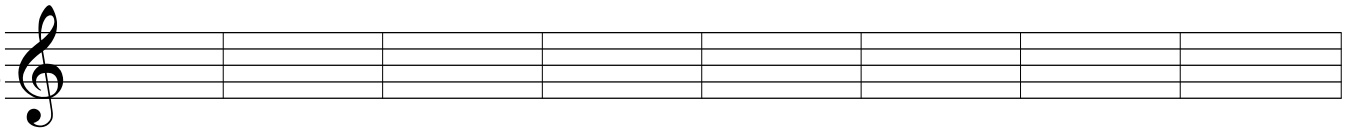

es1 dis1 des2 fis1 ais2 his2 gis1 as2

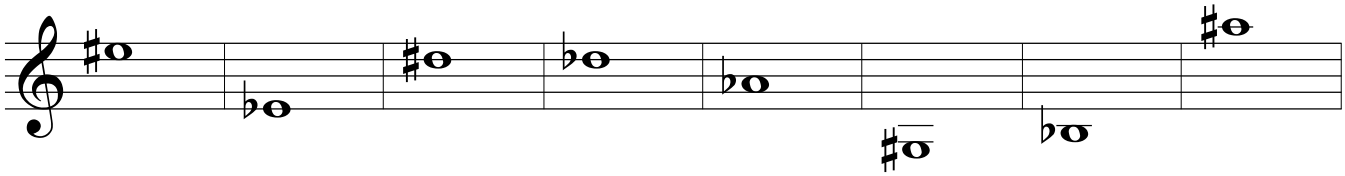

9.

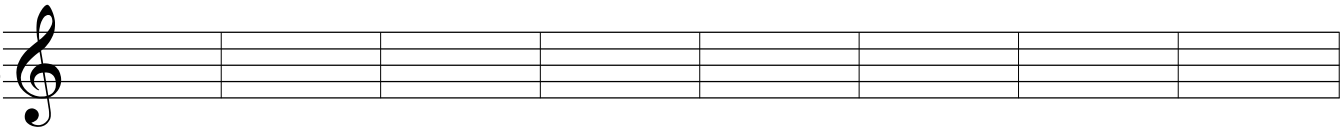

fis1 as2 es1 fes1 cis2 ces3 his1 ges1

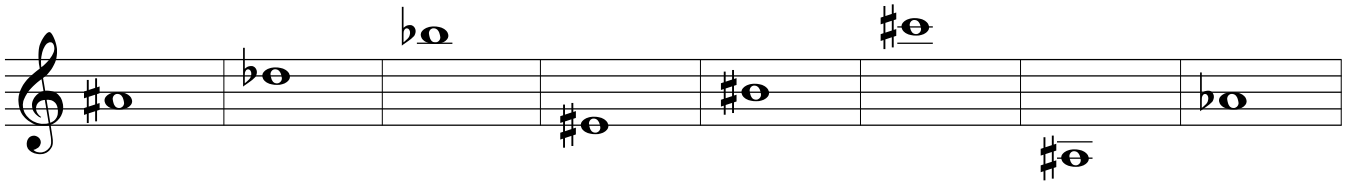

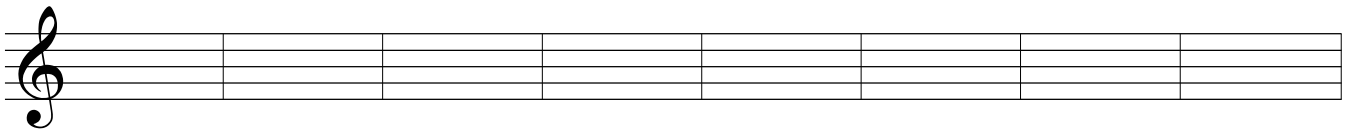

his2 e2 dis2 as2 fis2 b1 ais2 gis2

Procvič si zápis křížků a béček do notové osnovy:

10.

11.

12.

13.

A teď už bez nápovědy:

14.

15.

16.

17.

Doplň takty:

18.

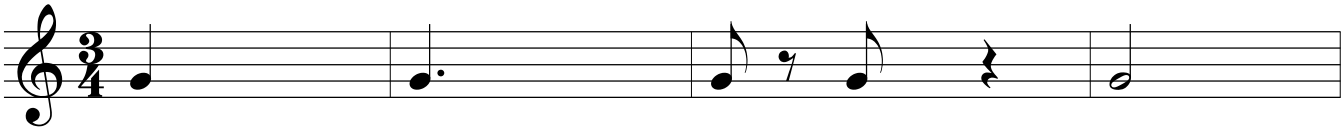

19.

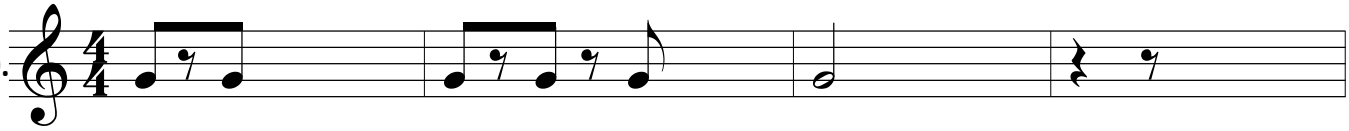

20.

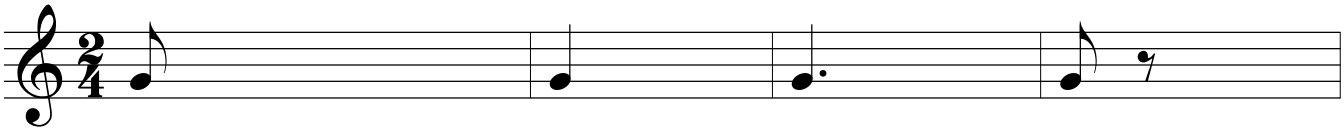

21.

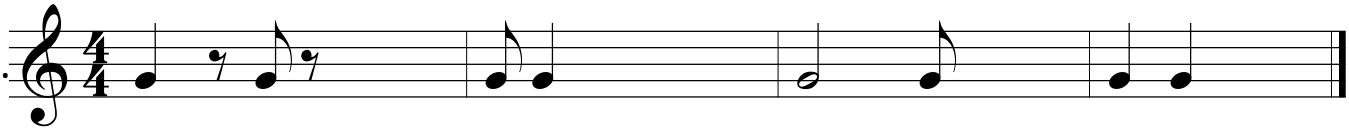

Vyjmenuj křížky a béčka, zapiš slovy:

_____

_____

Co dělá křížek s notou?

_____

Co dělá béčko s notou?

_____

6.kapitola

Zapiš nebo popiš noty:

1.

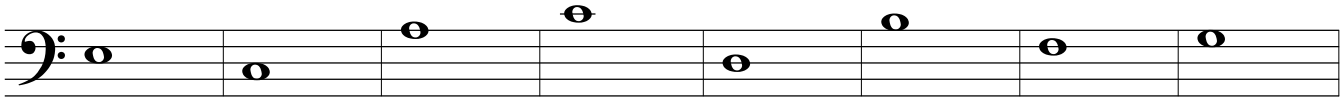

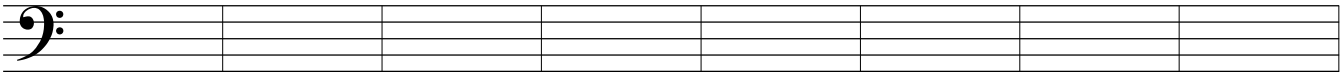

e g a c1 h e f c

2.

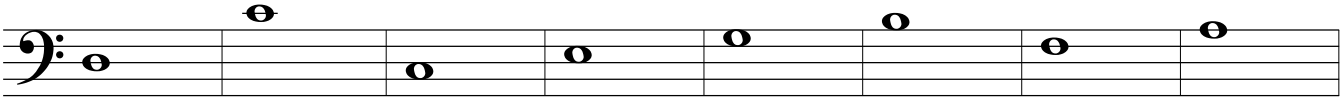

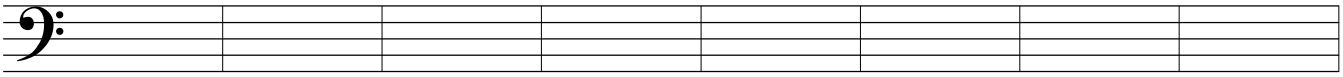

f c1 g a h e a c

3.

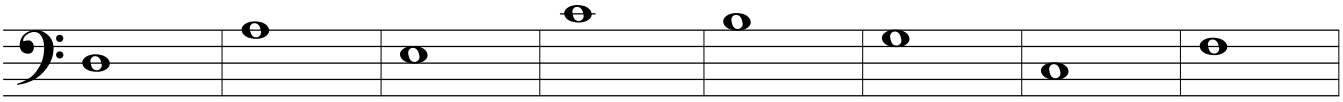

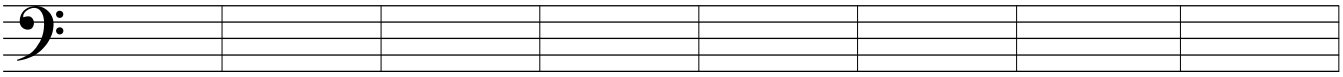

h e f c d a g c1

4.

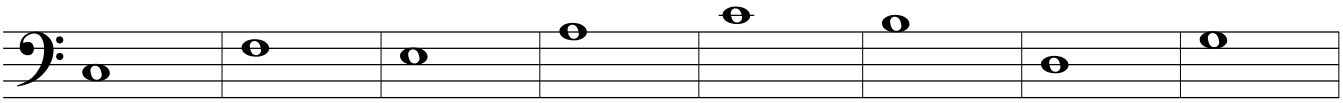

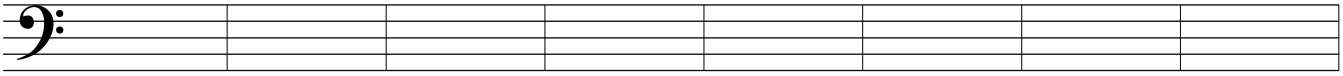

g c e c1 f a h d

5.

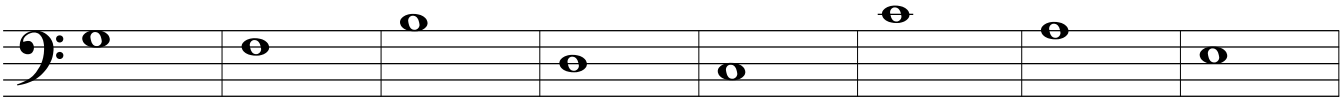

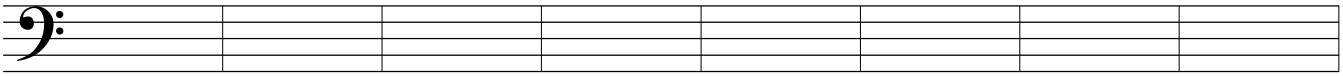

a c1 c f h d e g

6.

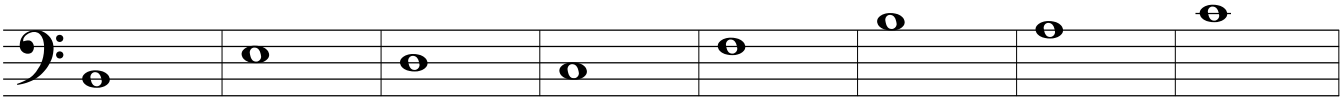

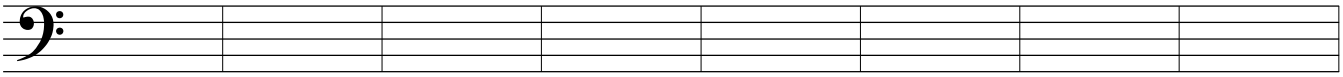

h c a f c1 d e g

7.

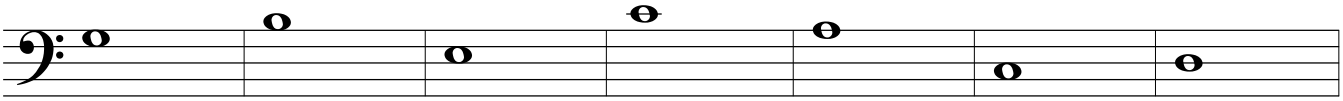

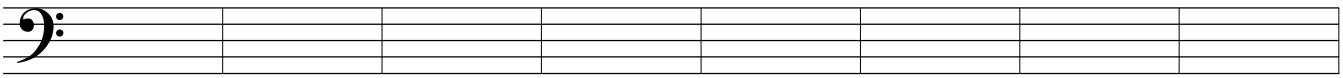

a c d f h c1 e g

8.

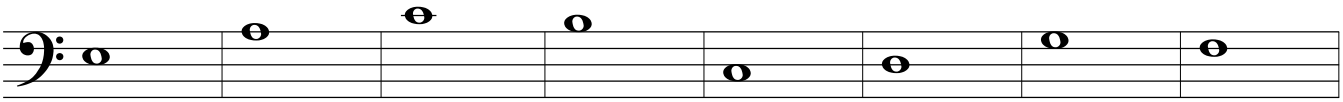

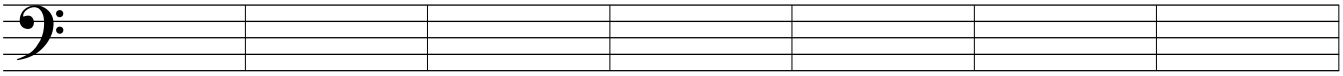

c1 e g a f c h

Doplň chybějící tóny stupnice a tónického kvintakordu. Sleduj předznamenání:

9.

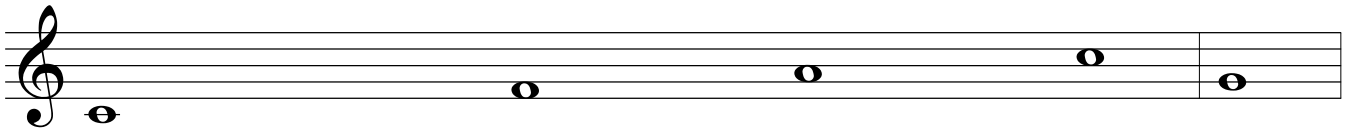

10.

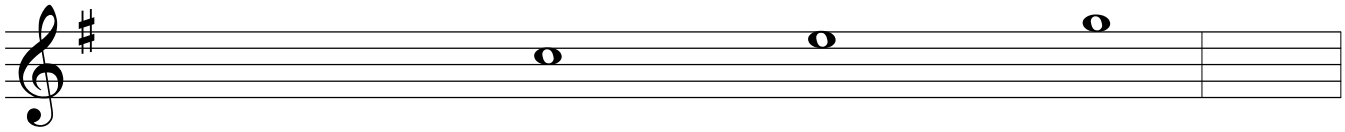

11.

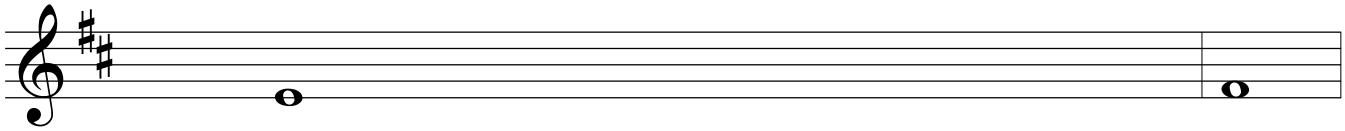

12.

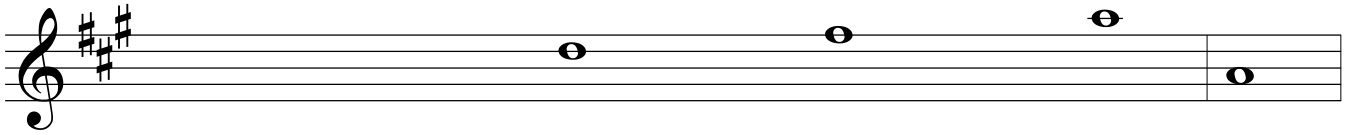

13.

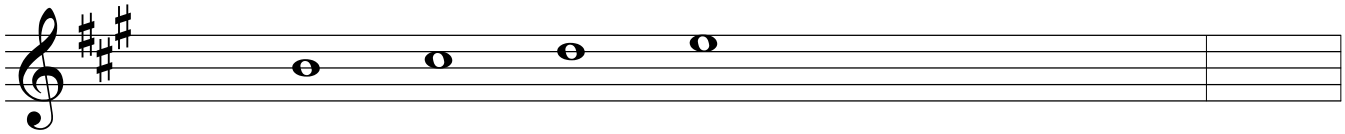

14.

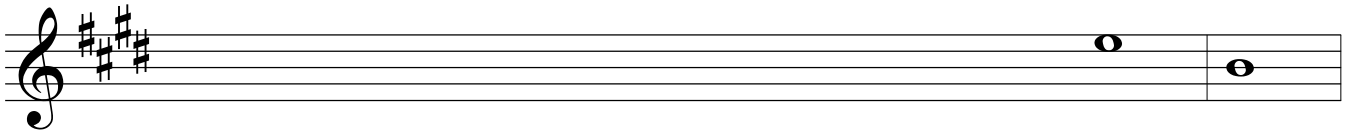

Zapiš stupnici a její tónický kvintakord. Nezapomeň na houslový klíč a předznamenání!

G dur

15.

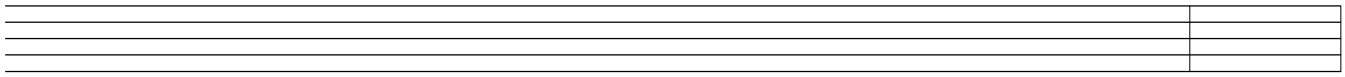

D dur

16.

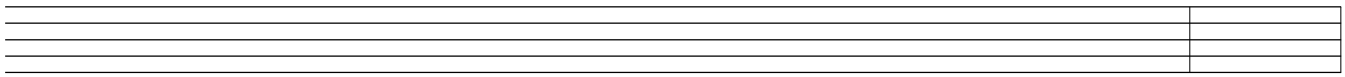

A dur

17.

E dur

18.

Doplň tóny stupnice a tónického kvintakordu.

19.

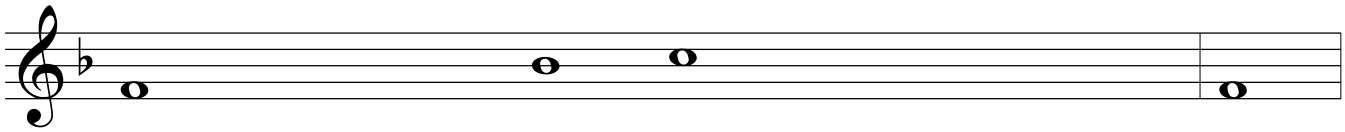

20.

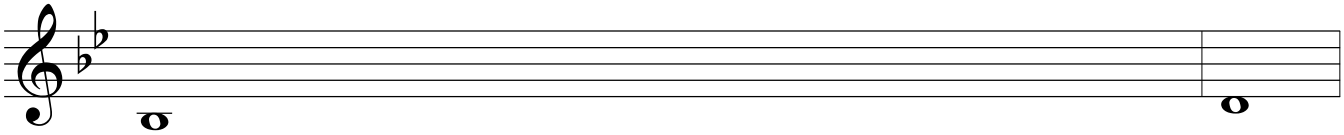

21.

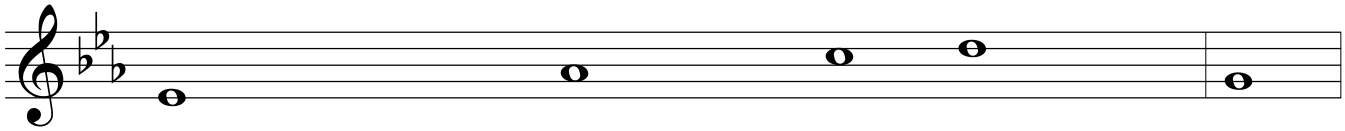

Zapiš stupnici a její tónický kvontakord:

F dur

22.

B dur

23.

Es dur

24.

As dur

25.

Zapiš následující stupnice. Na nic nezapomeň:

B dur

26.

E dur

27.

F dur

28.

Es dur

29.

D dur

30.

A dur

31.

C dur

32.

7.kapitola

Vytleskej rytmus:

1.

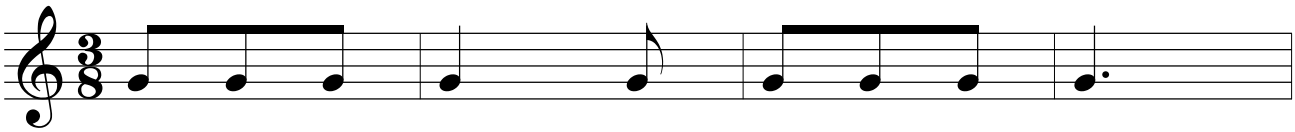

2.

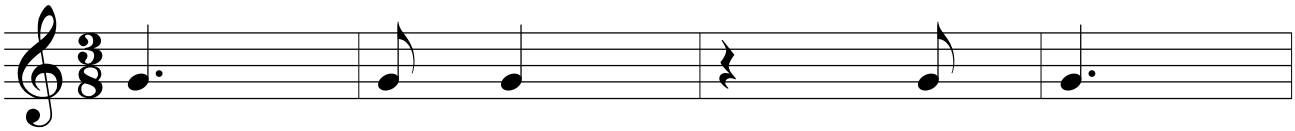

3.

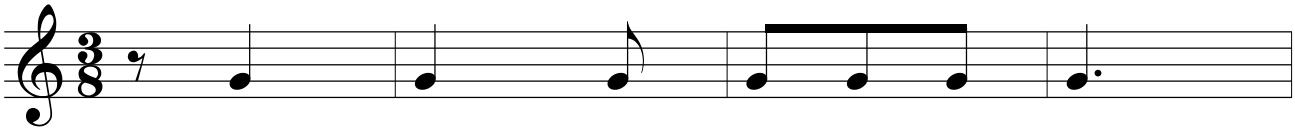

4.

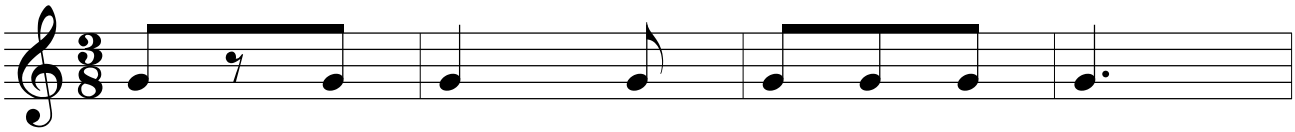

Doplň takty:

5.

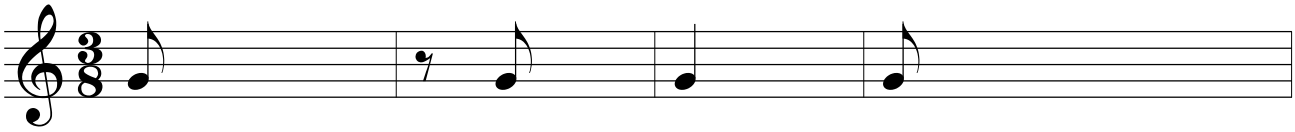

6.

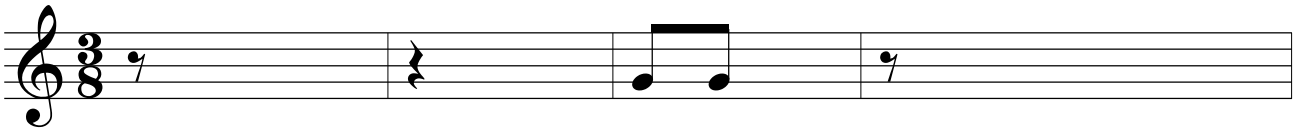

7.

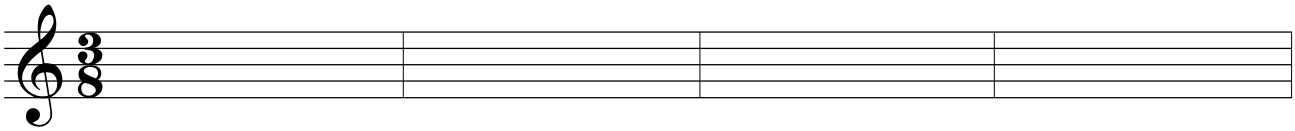

8.

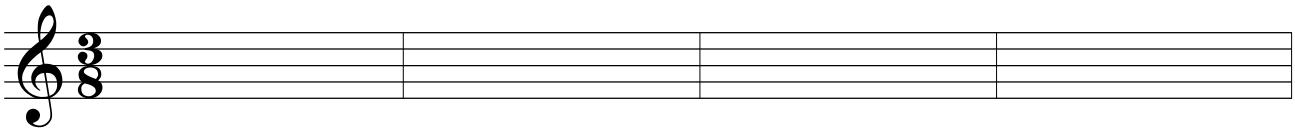

Vytleskej rytmus:

9.

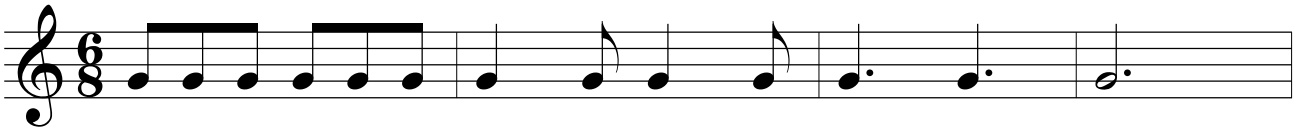

10.

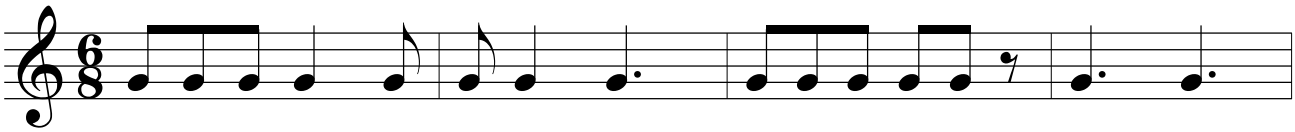

11.

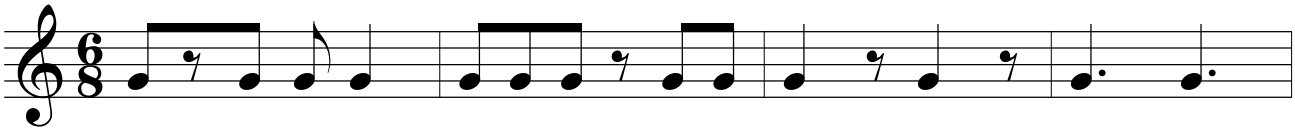

12.

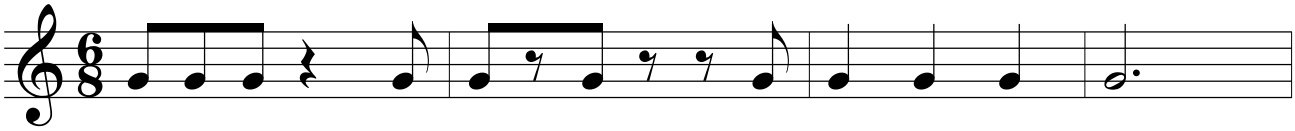

Doplň takty:

13.

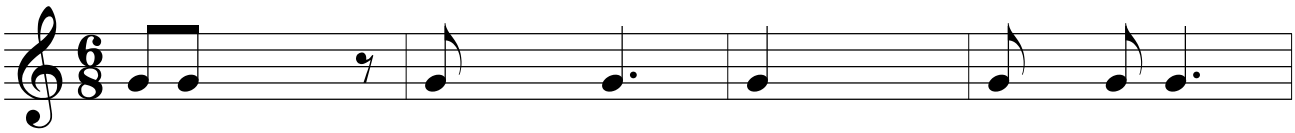

14.

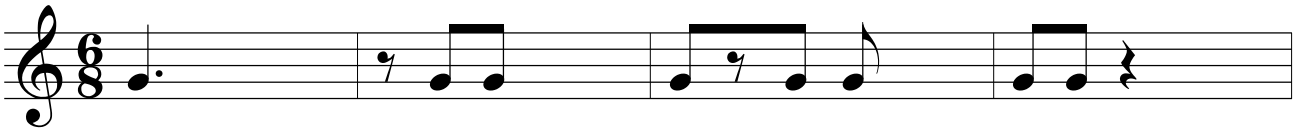

15.

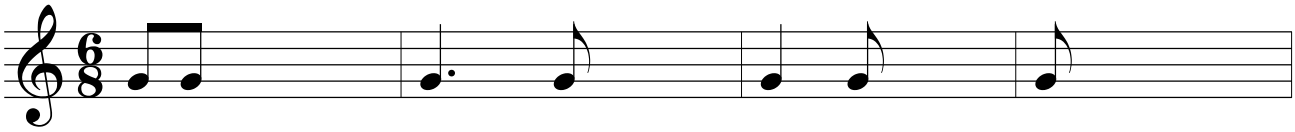

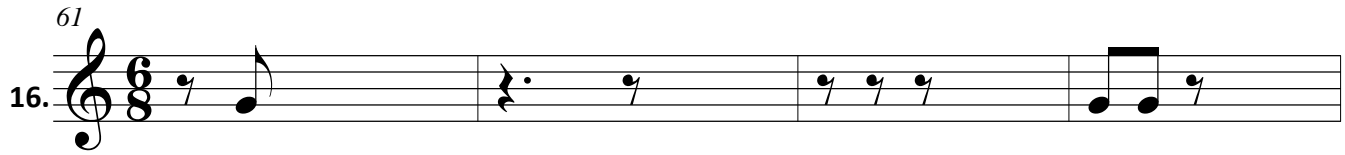

Zapiš nebo popiš noty:

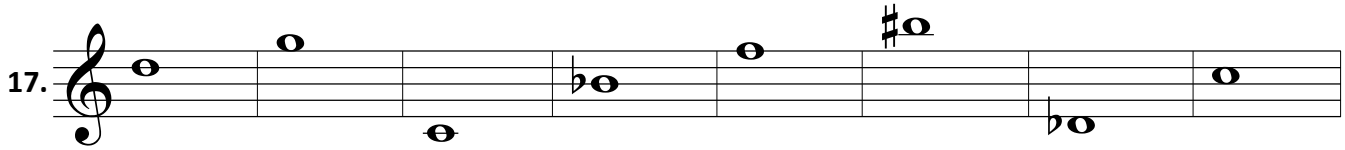

g es2 d1 c3 e2 a as fes1

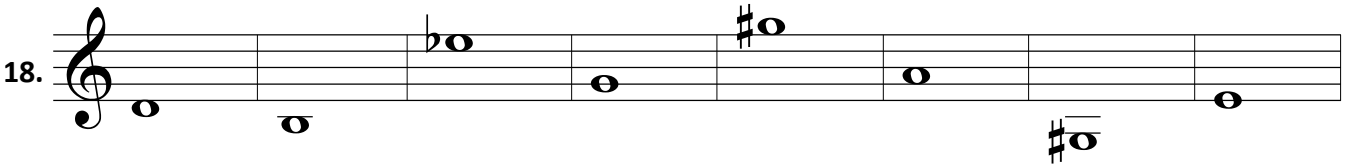

ais2 e1 ges2 h2 e2 as1 g h

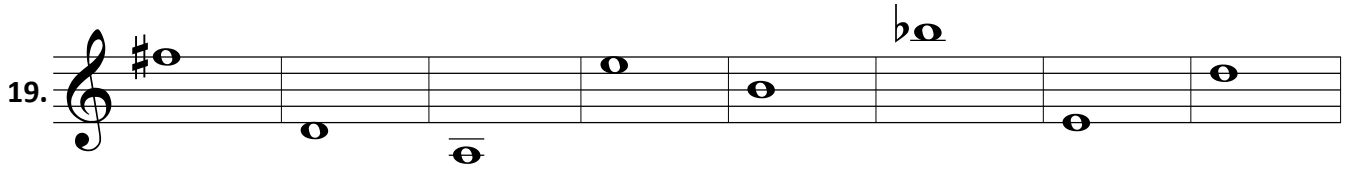

eis2 c1 cis2 hes2 h eis1 gis2 d2

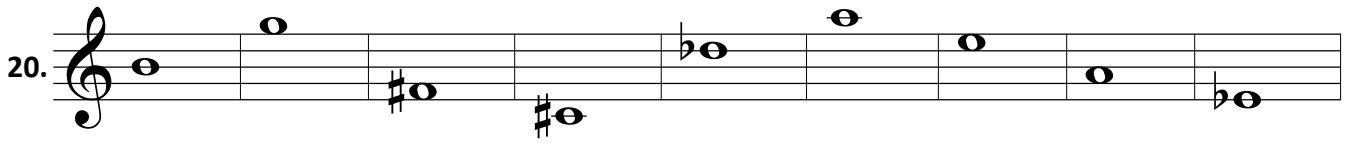

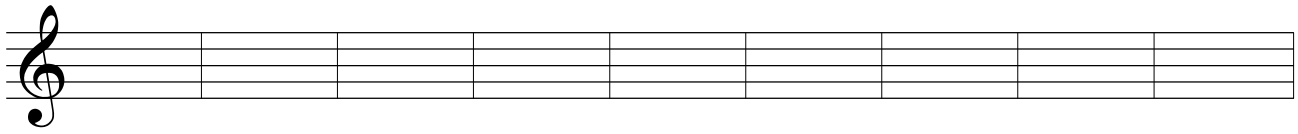

hes1 e1 a1 as2 g2 a ges eis1 e2

Doplň takty:

21.

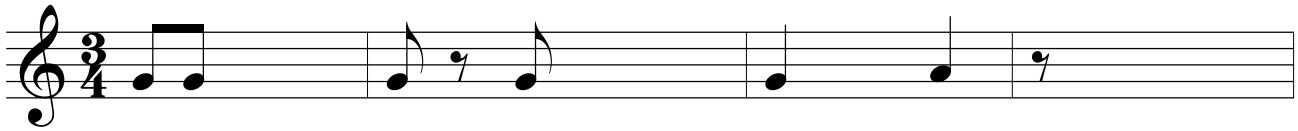

22.

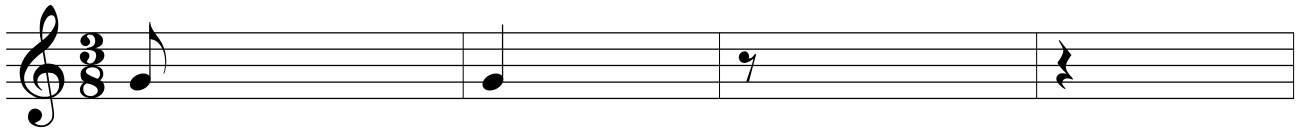

23.

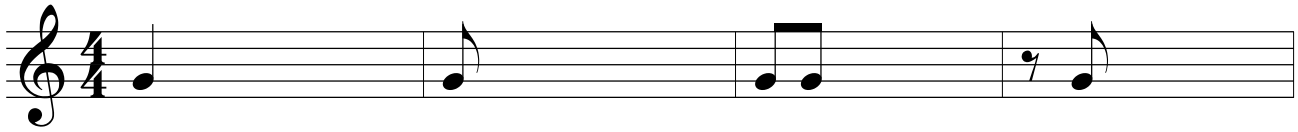

24.

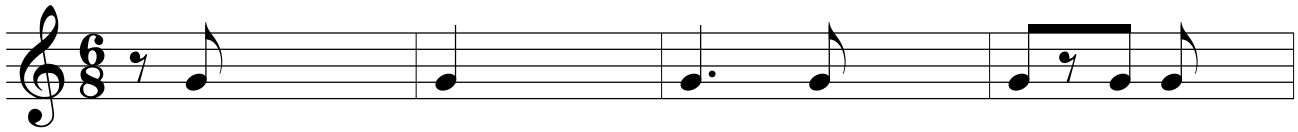

25.

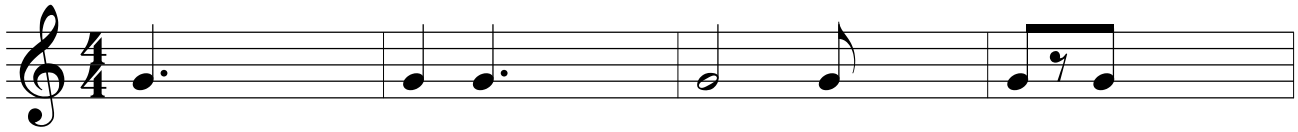

26.

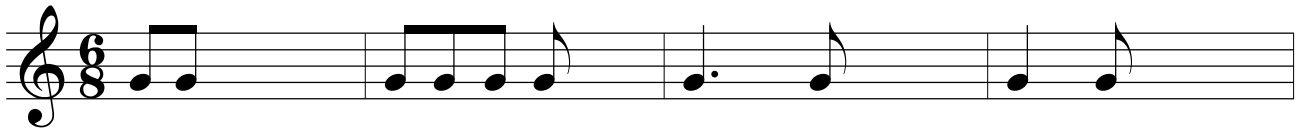

27.

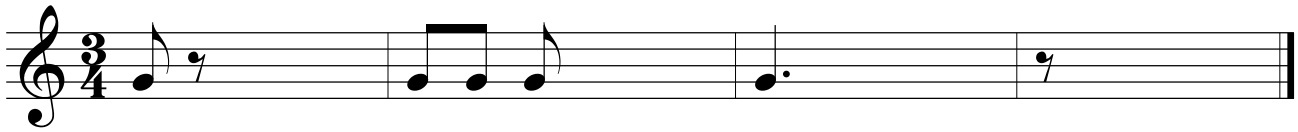

pololetní opakování
květen

Zapiš nebo popiš noty:

1.

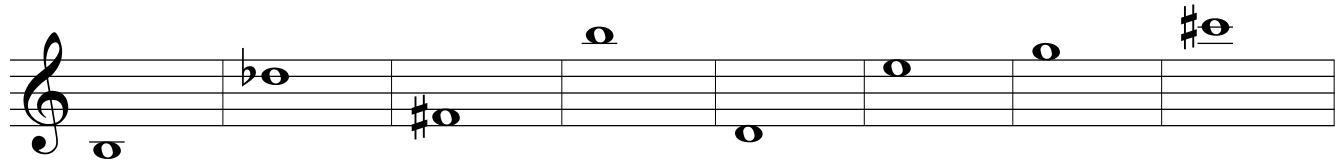

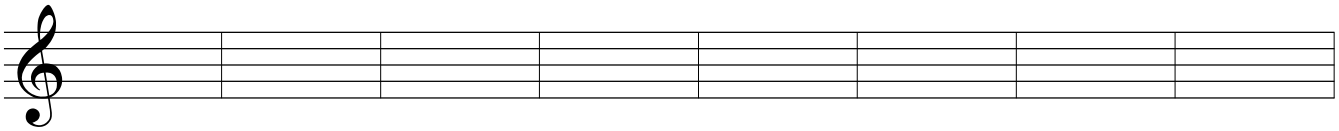

e1 a g2 fis1 es2 as eis2 hes1

2.

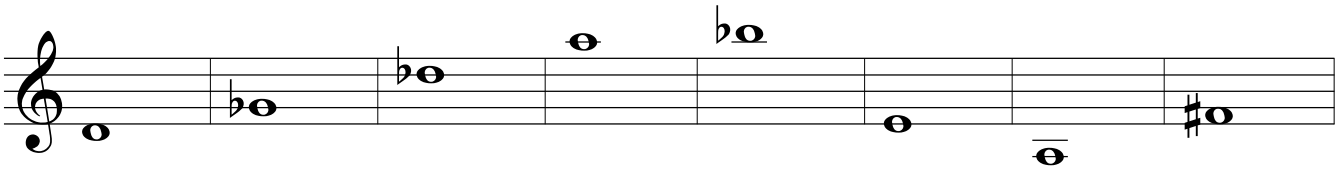

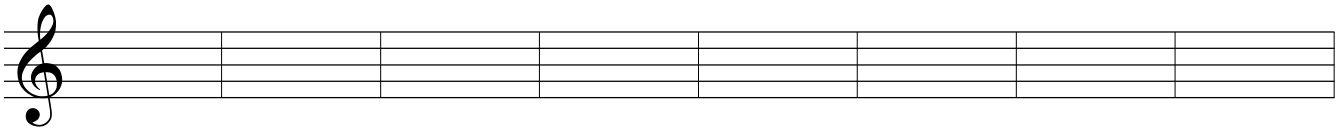

des2 h fis2 ges2 e1 dis2 e2 g1

3.

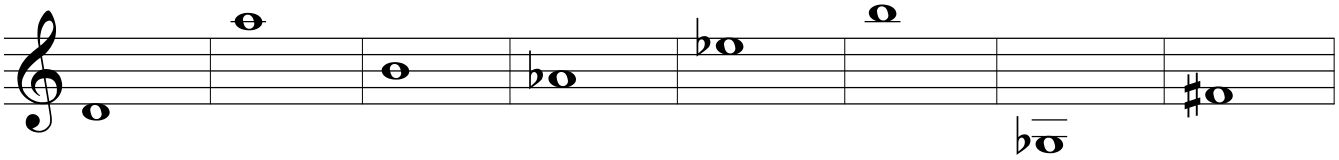

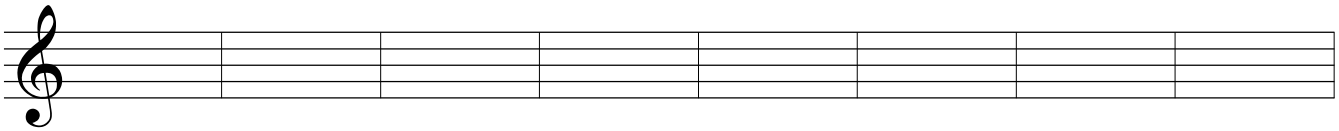

es1 fis1 g h fis2 eis2 his f2

4.

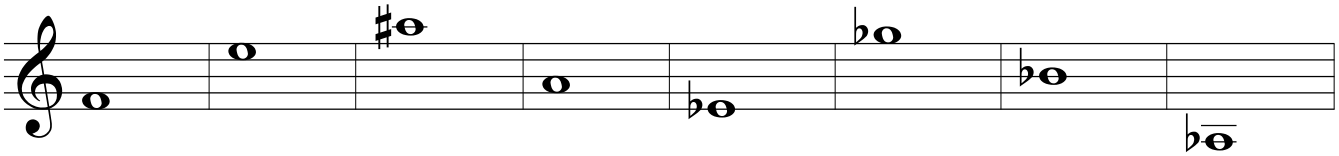

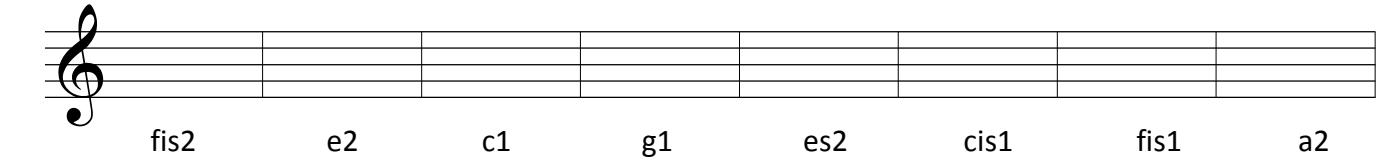
fis2 e2 c1 g1 es2 cis1 fis1 a2

5.

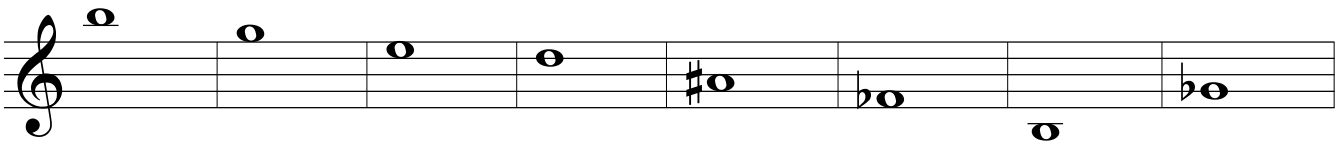

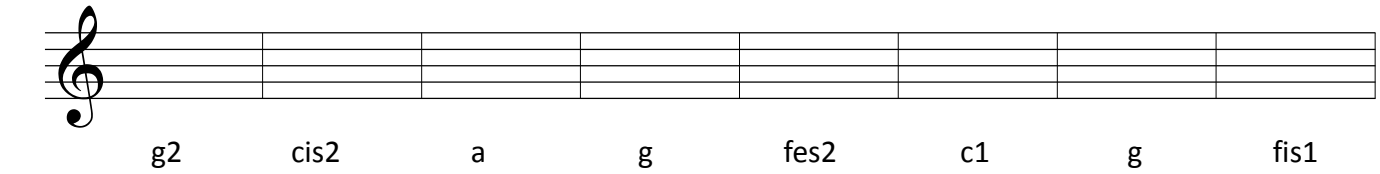
g2 cis2 a g fes2 c1 g fis1

6.

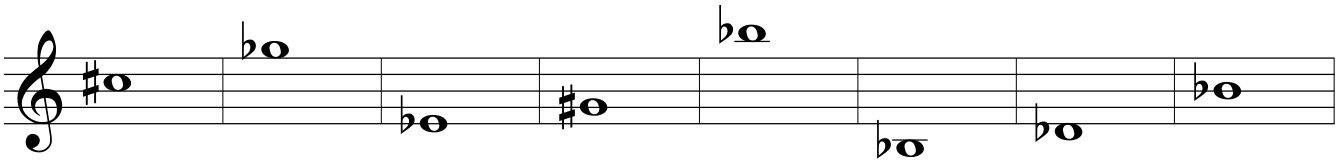

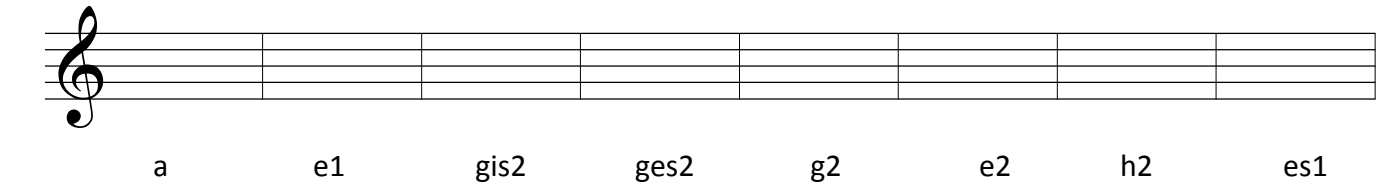
a e1 gis2 ges2 g2 e2 h2 es1

7.

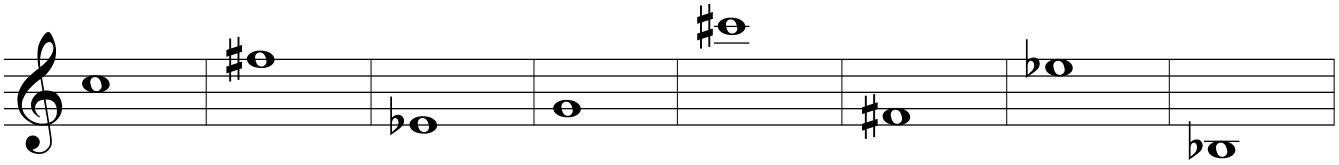

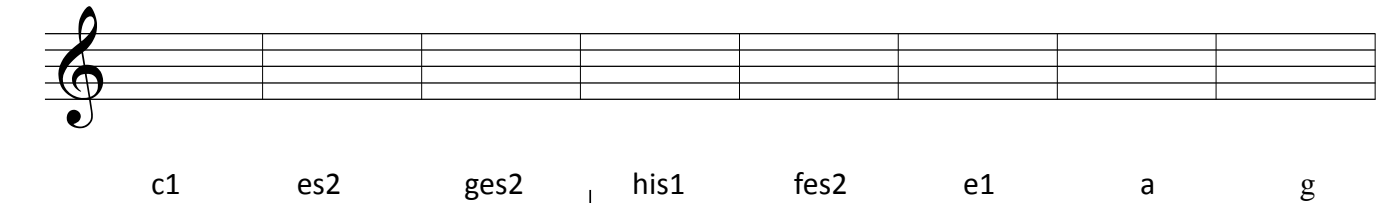
c1 es2 ges2 his1 fes2 e1 a g

8.

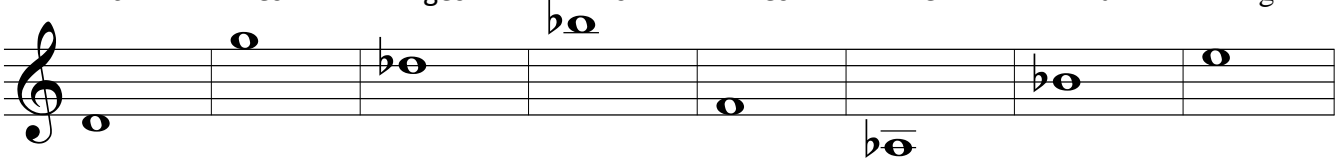

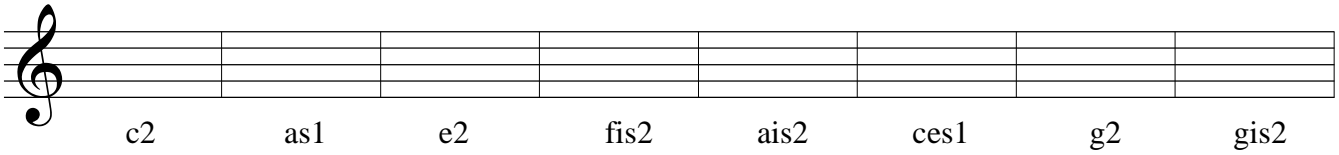

Doplň takty:

9.

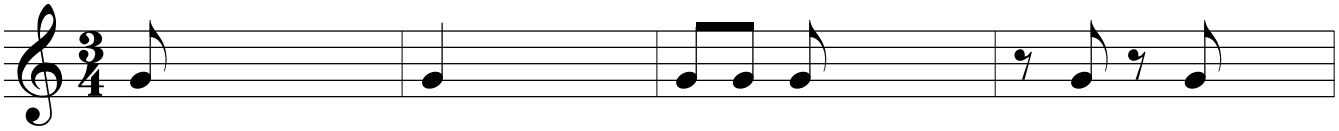

10.

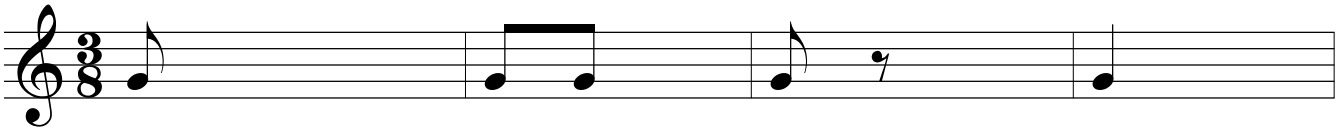

11.

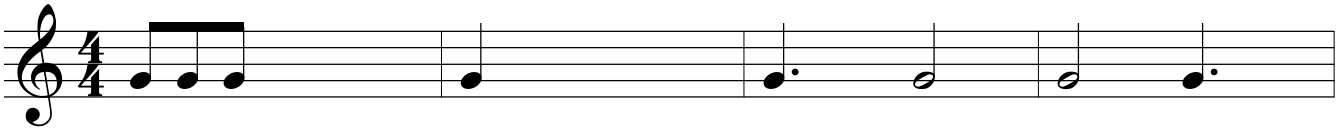

12.

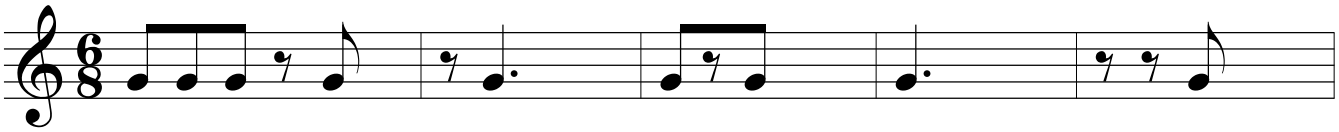

13.

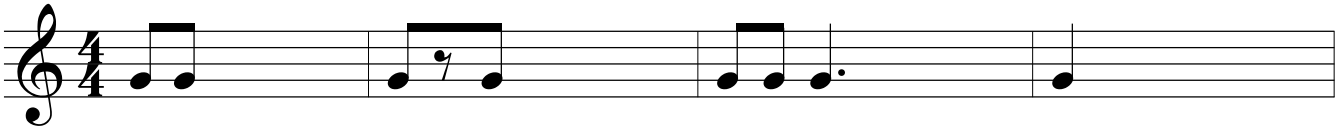

14.

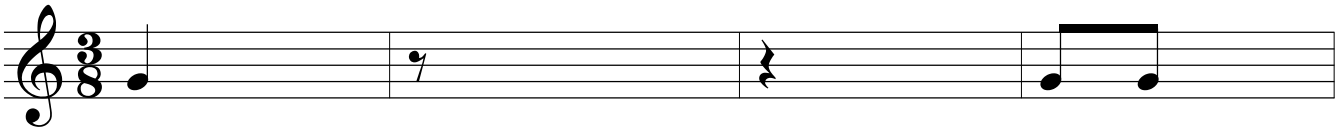

15.

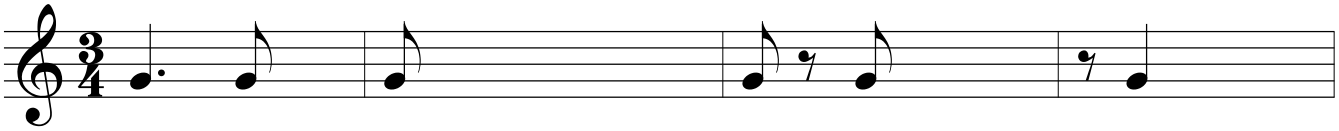

16.

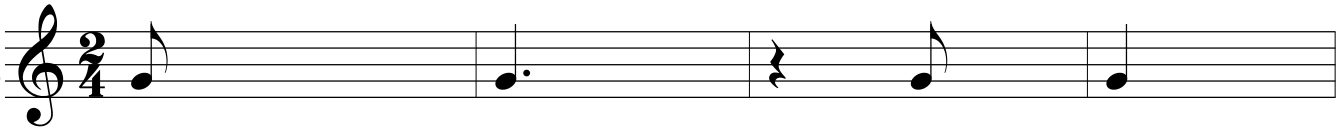

17.

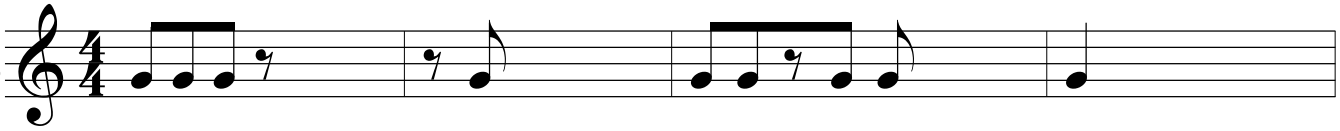

18.

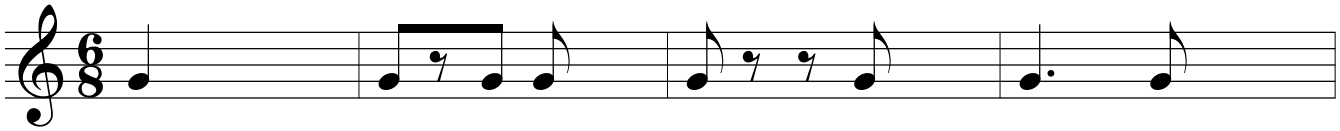

19.

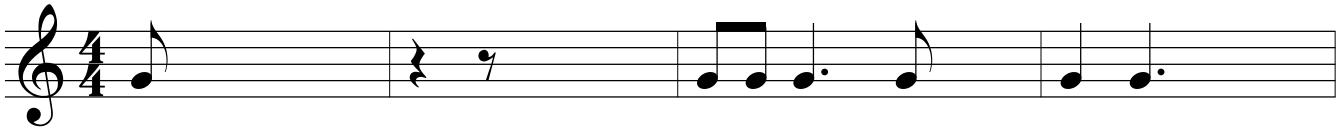

20.

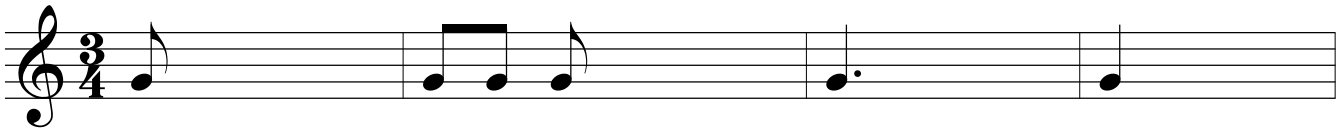

21.

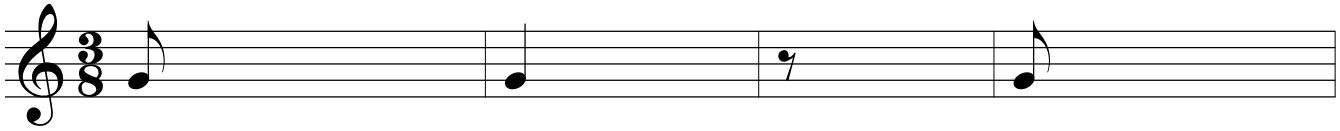

22.

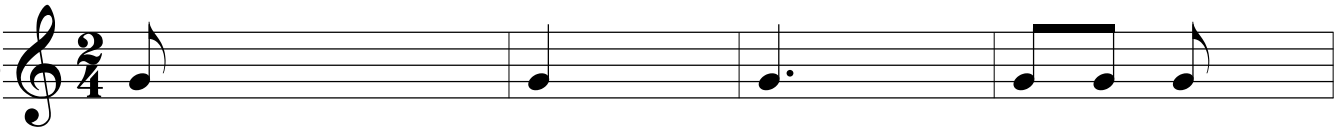

23.

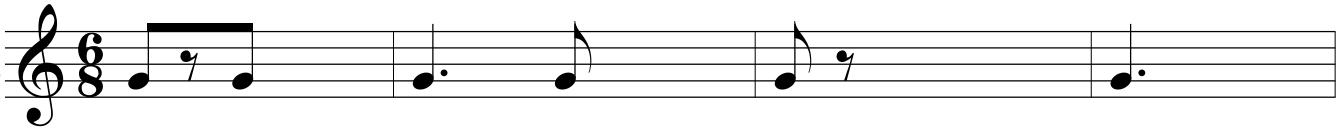

24.

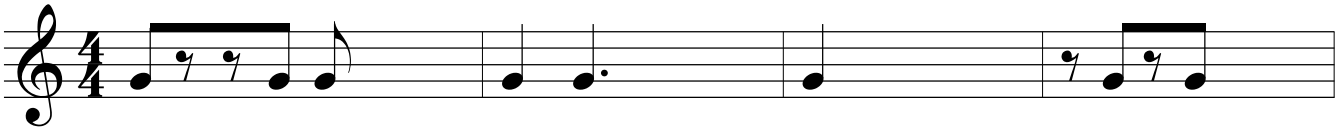

Doplň noty do stupnice a vytvoř T5:

25.

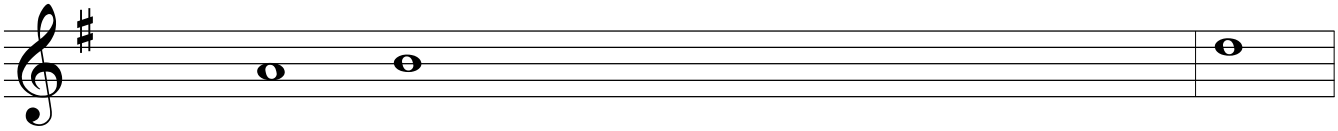

Doplň noty do stupnice. Vytvoř T5:

26.

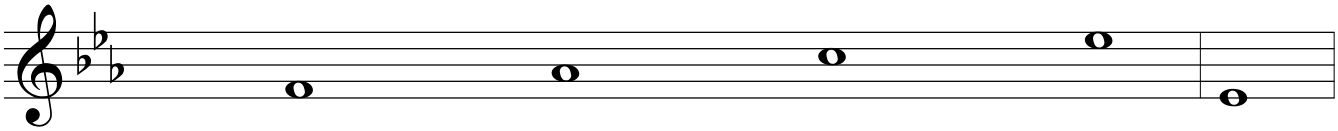

Zapiš stupnici B dur a vytvoř T5:

27.

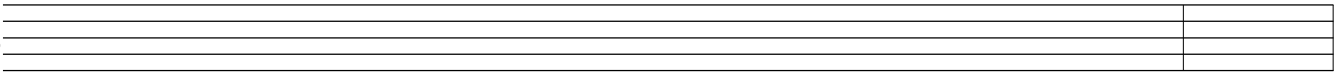

Zapiš stupnici podle předznamenání. Vytvoř T5:

28.

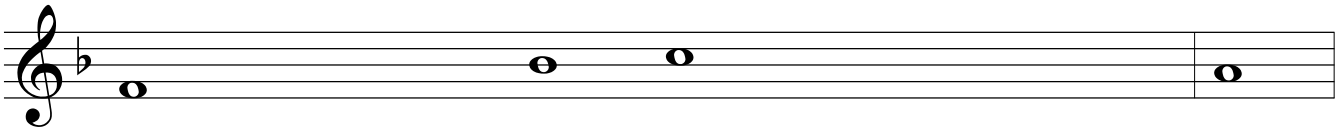

Zapiš stupnici Es dur. Vytvoř T5:

29.

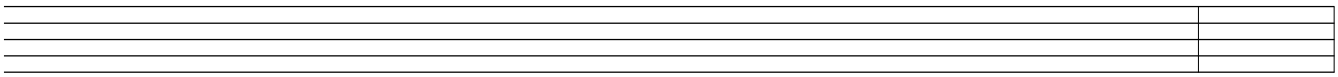

Zapiš stupnici A dur. Vytvoř T5:

30.

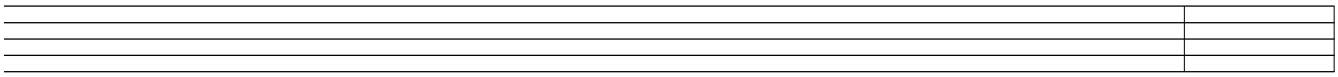

Zapiš stupnici podle předznamenání. Vytvoř T5:

31.

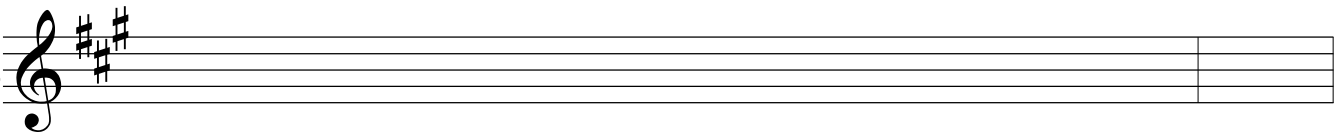

32.

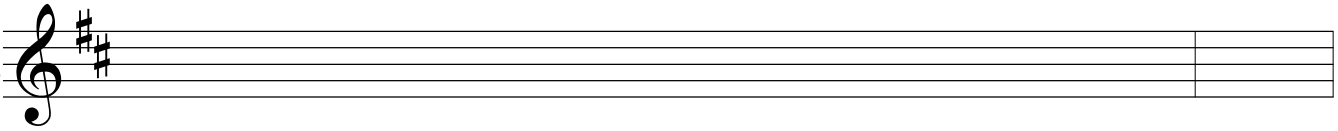

Doplň předznamenání a název stupnice:

33.

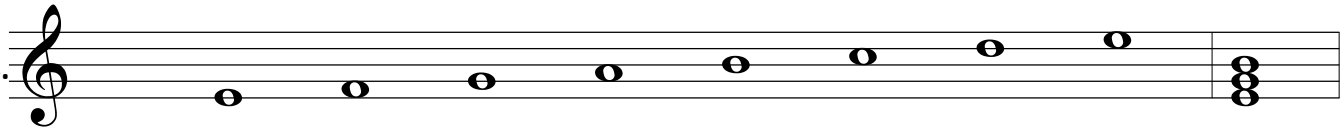

Zapiš stupnici A dur. Vytvoř T5:

34.

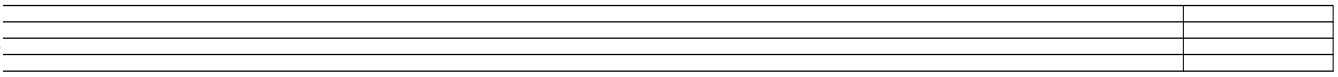

Zapiš stupnici D dur. Vytvoř T5:

35.

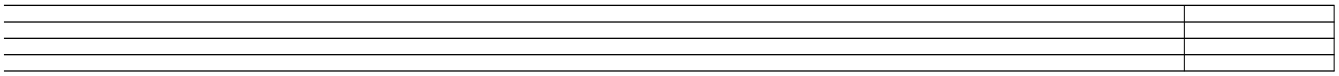

Zapiš předznamenání a název stupnice:

36.

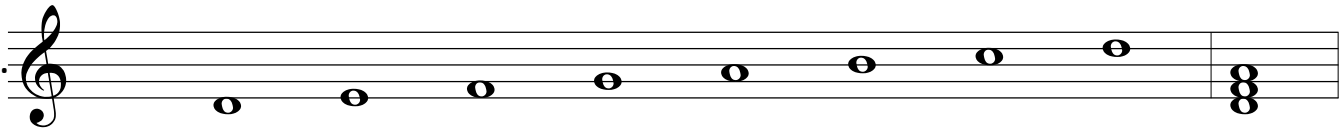

Zapiš stupnici G dur. Vytvoř T5:

37.

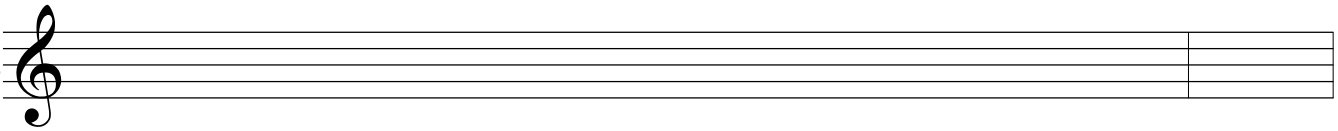

Zapiš stupnici F dur. Vytvoř T5:

38.

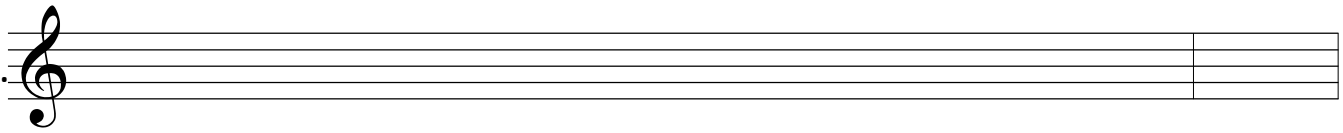

39.

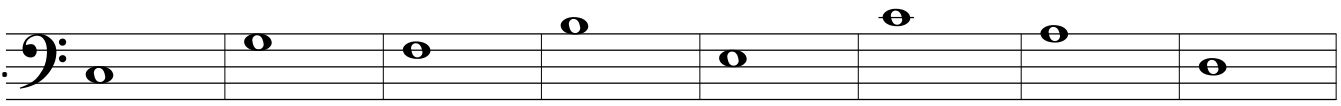

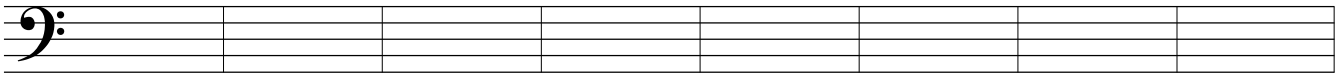

a e g d c1 h f c

40.

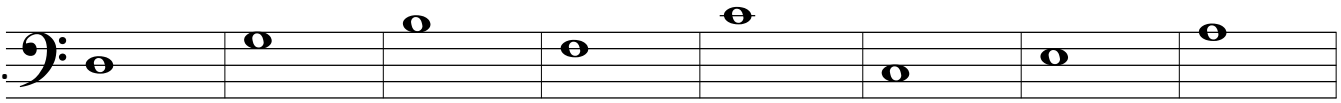

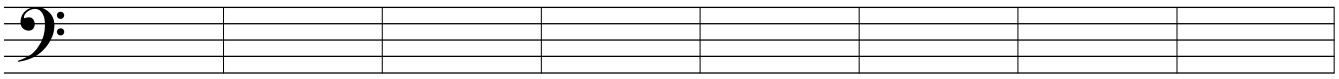

f a d c c1 g h e

41.

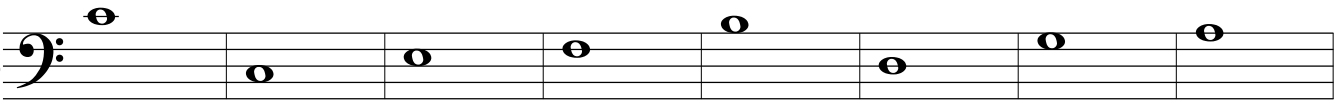

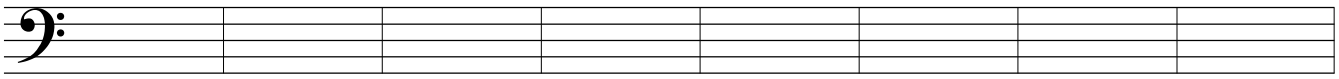

e h c a f c1 d g

42.

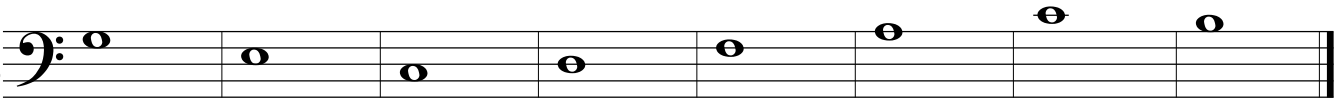